පළාත් අධ්‍යාපන දෙපාර්තමේන්තුව - උතුරු මැද පළාත
மாகாணக் கல்வித் திணைக்களம் - வட மத்திய மாகாணம்
DEPARTMENT OF EDUCATION – NORTH CENTRAL PROVINCE

SECOND TERM TEST - 2019

Western Music

Grade **07**

School : .....

Name of the Student/ Index No : .....

.....

Time : **02** hrs.

Part - I

- **Answer all the questions. On this paper it self.**
- **Underline the most suitable answer.**

01. Which would be a muslim religious festival?
    i. Ramasan ii. Deepavali
    iii. Christmas iv. Wesak

02. The "Natheswaram" is used for,
    i. Temple ii. Church
    iii. Kovil iv. Muslim church (Mosque)

03. The "Udekkiya" is used for,
    i. Baila ii. Viridu
    iii. Bali iv. Folk song

04. "Baroque Period" belongs to,
    i. 1600 – 1750 ii. 1750 – 1820
    iii. 1820 – 1900 iv. 1900 – 2018

05. Waltz is a,
    i. March ii. Song
    iii. Dance iv. Bali

06. A solo piece performed by,
    i. One person ii. Three person
    iii. Two person iv. Four person

07. All players followed the ..... Directions and played accordingly in the orchestra,
    i. 1st violinist ii. 2nd violinist
    iii. Conductor iv. Band master

08. How many main section found in the orchestra?
    i. 4 ii. 3 iii. 2 iv. 5

09. The " Semibreve" note has,
    i. One beat ii. Four beat
    iii. Three beat iv. Two beat

10. The Tone consists of,
    i. Two semitone ii. Three semitone
    iii. One semitone
    iv. Five semitone

Education NCP - www.edncp.lk

11. This hand movement used for,
    i. Two beats
    ii. Three beats
    iii. Four beats
    iv. One beats
12. Rest notes indicates by,
    i. Silent beat
    ii. Singing beat
    iii. Playing beat
    iv. Claping beat

13. Three beats time is called,
    i. Duple time
    ii. Triple time
    iii. Quadruple time
    iv. Quinted time
14. Sign term is, '***ff***'
    i. Pianissimo
    ii. Mezzo piano
    iii. Mezzo forte
    iv. Fortissimo
15. 1 2 | 1 2| 1 2 | 1 2 | Rhythm is called,
    i. Duple Rhythm
    ii. Triple Rhythm
    iii. Single Rhythm
    iv. Quadruple Rhythm
16. "Thammettama" and " Devula" used for,
    i. Magul bera vadana
    ii. Hewisi vadana
    iii. Church music
    iv. Vesak Bethigee
17. The sharp sign is indicated by,

    i. b
    ii. #
    iii. ♮
    iv. X

18. Two quaver notes make a,
    i. Minim note
    ii. Crotchet note
    iii. Semibreve note
    iv. Quaver note
19. "48 prelude and Fuges" composed by,
    i. J.S. Bach
    ii. G.F. Handel
    iii. George Gershwin
    iv. Chopin
20. The given note is,
    i. B
    ii. A
    iii. D
    iv. G

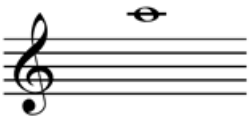

Education NCP - www.edncp.lk

Part II

01. What are the religious places (wirship) of those religious.
    i. Buddism - .....
    ii. Islam - .....
    iii. Hindu - .....
    iv. Christianity - .....

(4 x 3) Marks 12

02. Write one watch hut song (pal kavi) and one miner's song (pathal kavi)
    i. Wach hut song (pal kavi)

    ii. Miner's song (pathal kavi)

(12 Marks)

03. (a) Name two composers of Baroque period?
    i. .....
    ii. .....

    (b) Name two composition of J.S. Bach and G.F. Handel

    J.S. Bach

    i. .....
    ii. .....

    G.F. Handel

    i. .....
    ii. .....

(12 Marks)

Education NCP - www.edncp.lk

04.

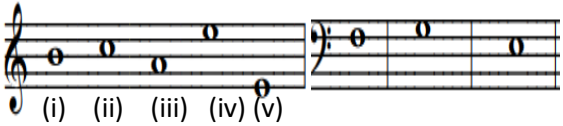

(a) Name the following notes (Letter names)

i. .....
ii. .....
iii. .....
iv. .....
v. .....
vi. .....
vii. .....
viii. .....

(b)

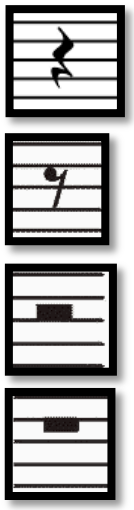

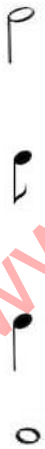

Match "A" with "B"

05.

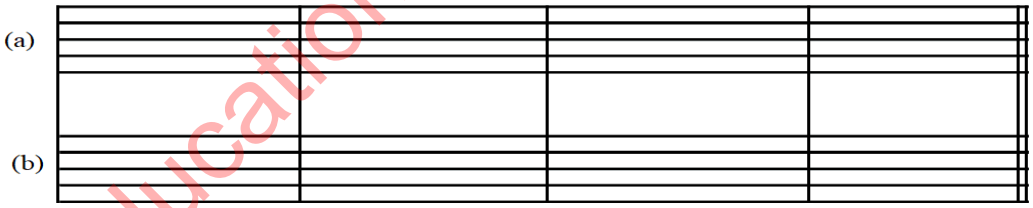

Write the following in the given staves as instructed.

(Marks 12)

i. At (a) write the "G" clef, as (b) write the "F" clef.
ii. Write the correct time signature in both staves so that it states "Two crotchet beats in a bar)
iii. Write the following notes as crotchet in the treble stave.
1st bar – C in a space / E in a space
2nd bar – F in a space / B on a line
3rd bar – G on a line / A in a space
4th bar – G on a line / C in a space
iv. Write the following notes in the Bass stave.
1st bar - C in a space as a minim
2nd bar – B on a line as a minim
3rd bar – G in a space as a minim
4th bar – E in a space as a minim (Marks 12)

Education NCP - www.edncp.lk

PAST PAPERS WIKI

LOL.lk
Learn Ordinary Level

විභාග ඉලක්ක පහසුවෙන් ජයගන්න

පසුගිය විභාග ප්‍රශ්න පත්‍ර

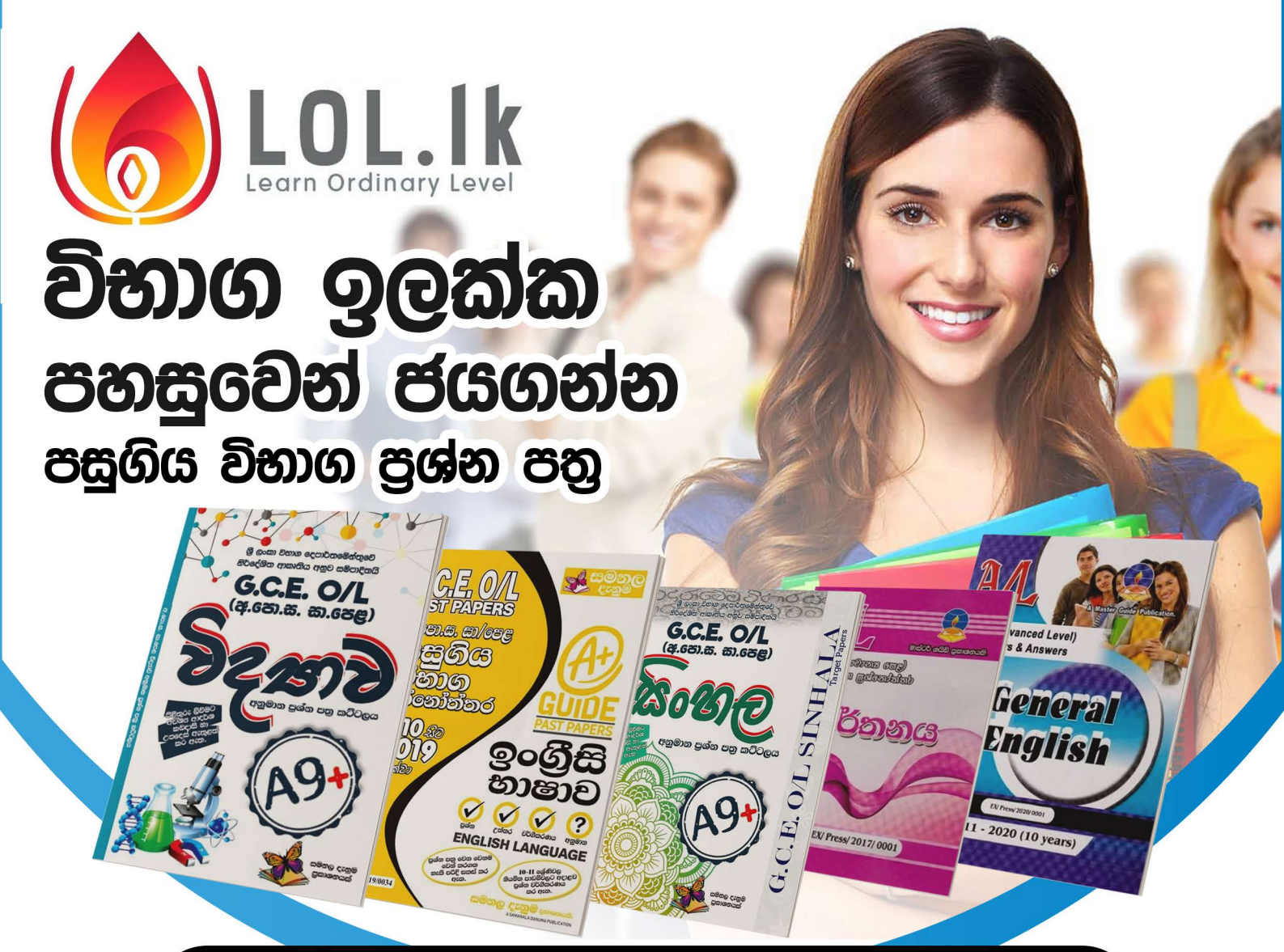

• Past Papers • Model Papers • Resource Books
for G.C.E O/L and A/L Exams

සමනල දැනුම

Knowledge Bank Publications

විභාග ඉලක්ක ජයගන්න
Knowledge Bank

Master Guide

WWW.LOL.LK

HOME DELIVERY

CASH ON DELIVERY

Whatsapp contact
+94 71 777 4440

Website
www.lol.lk

Order via WhatsApp

071 777 4440