සියලු ම හිමිකම් ඇවිරිණි / All Rights Reserved

වයඹ පළාත් අධ්‍යාපන දෙපාර්තමේන්තුව
Provincial Department of Education - NWP

දෙවන වාර පරීක්ෂණය - 11 ශ්‍රේණිය - 2023
Second Term Test - Grade 11 - 2023

WESTERN MUSIC - I

Time 01 hour

Name / Index No -:

- **Answer all the questions.**
- **From each of the questions 01 to 40. pick one of the alternatives (1), (2), (3),(4) which you consider is correct or most appropriate.**
- **Mark a cross (x) on the number corresponding to you choice in the answer sheet provided.**

01. What is the tonic major of A minor

(1) B major (2) A major (3) C major (4) F# major

02.

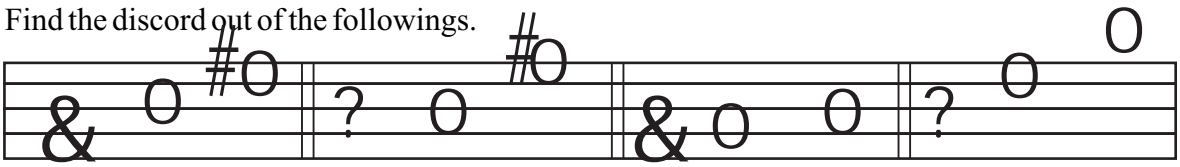

Find the discord out of the followings.

(1) (2) (3) (4)

03. What is the time signature used in Alla breve ?

(1) $\frac{4}{4}$ (2) $\frac{2}{2}$ (3) $\frac{3}{8}$ (4) $\frac{4}{4}$

04.

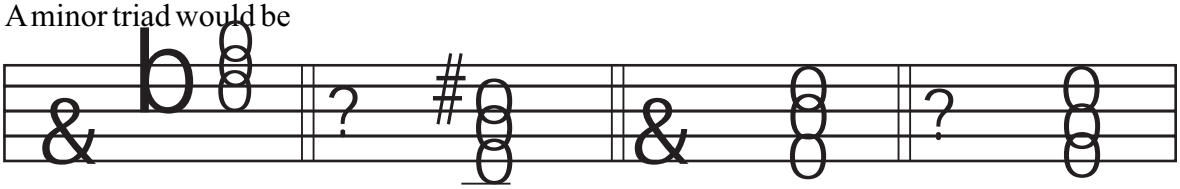

A minor triad would be

(1) (2) (3) (4)

05.

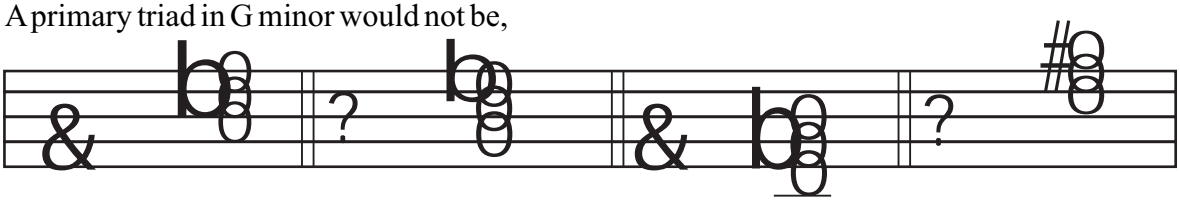

A primary triad in G minor would not be,

(1) (2) (3) (4)

06. In a V^7 chord "d" is used for,

(1) root position (2) 1st inversion (3) 2nd inversion (4) 3rd inversion

07. Which of the following indicate articulation ?

(1) Pause (2) Crescendo (3) Staccato (4) ritardando

08. Which of the following rhythms is grouped correctly ?

(1) 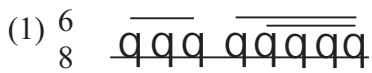

(2) 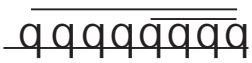

(3) 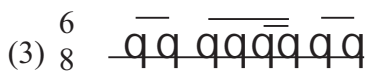

(4) 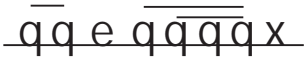

09.

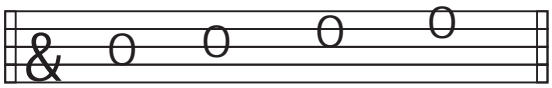

Which of the following two Major scales has the given tetra chord?

(1) C Major / G major (2) C Major / A Minor

(3) C Major / F major (4) C Major / G minor

10. Which of the following is the letter name of the note on the 3rd leger line above the bass staff?

(1) F (2) D (3) B (4) G

11. Which of the following is not a Musical

(1) My fair lady (2) The wizard of OZ (3) 1812 overture (4) Sound of music

12. A non rhythmical lyrical chant in Nadagam is know as,

(1) Innisaya (2) Thanama (3) Dohora (4) Deepchandi

13. What is the word called for "මාත්‍රා" in western notation.

(1) Bar (2) barline (3) beat (4) note

14. Which of the composer has written programme music ?

(1) Bach (2) Lizt (3) Chopin (4) Schubert

15. What are the instruments used for "Pop Groups"

(1) Lead guitar, rhythm guitar, bass guitar, drum kit

(2) bass guitar, drum kit. piano, lead guitar

(3) Lead guitar, Harp, Saxophone, drum kit

(4) Bass guitar, Saxophone, drum kit, rhythm guitar

16. Which of the following is the wind Indian instrument ?

(1) Nadeswaram (2) Flute (3) Tampura (4) Esraj

17. What is the form used in 1st movement in a sonata ?

(1) Sonata Form (2) Rondo form (3) Variation form (4) Ternary form

18. Which of the following is not a key board instrument ?

(1) Clavichord (2) Timpani (3) Harpsichord (4) Paino

19. Which of the following is not a characteristic of the Modern period,

(1) chromatic harmony (2) Unusual sound effects

(3) Syncopated rhythm (4) music based on feelings and imotions.

20. What is the work based on the Russian Revolution ?

(1) Carnival of Animals (2) Ari on G string

(3) 1812 overture (4) Aida

21. Which of the following work composed in Modern period.

(1) Watz in D♭ (2) Fidelio (3) Rite of spring (4) Swan lake

22. Which of the following is not a type of jazz?

(1) Dixieland music (2) New Orleans music

(3) Swing music (4) Lied music

23. Which of the Following composer was a critic and edited "The New Journal for music magazine"

(1) Schumann (2) Schubert (3) Mendelsshon (4) Wagner

24. Which of the following composer and a pianist who made major contributions to "Ethnomusicology"

(1) Bela Bartok (2) Stravinsky (3) Chopin (4) Liszt

25. Which of the following are Impressionistic composers.

(1) Beethoven, Mozart (2)Chopin, Liszt

(3) Debussy, Ravel (4) Britten, Stravinsky

26. A composer who wrote hundreds of songs Known by the German Lieder.

(1) Bach (2) Mozart (3) Schubert (4) Schumann

27. Another name for left pedal is

(1) Sustaining pedal (2) Una corda

(3) Right pedal (4) Loud Pedal

28. Which instrument is held at a right angle inserting the right hands in to the bell shaped end.

(1) Trumpet (2) French horn (3) Cor Anglais (4) Tam Tam

29. Which of the following instruments has two "*f*" holes on the main part of it's body.

(1) Violin (2) Piccolo (3) Clarinet (4) French Horn

30. Which of the following instrument can get glissando effect mostly ?

(1) Trombone (2) Tuba (3) Bass drum (4) Clarinet

31. Which of the following instruments is also called "Hautbois" ?

(1) Cor Anglais (2) Horn in F (3) Oboe (4) Bassoon

32. Which instrument sounds a perfect 5th lower than the played note ?

(1) Piccolo (2) Cor Anglais (3) Clarinet (4) Double Bassoon

33. In which given form "Harmonious black smith" written

(1) Ternary Form (2) Variation Form (3) Binary From (4) Rondo Form

34. Which of the following describes an Oratorio ?

(1) An instrumental composition.

(2) A musical story with acting and voice

(3) A biblical story set to music and voice

(4) A dramatic composition with music and drama.

35. Which of the following is the false statement about pentatonic scale

(1) The pentatonic scale has only 5 notes.

(2) It contains no semitones.

(3) It does not use the 4th note and the 7th

(4) It contains only tones.

36. Which of the following Italian words has the same meanings

(1) Adagio, Allegro (2) Crescendo, Decrescendo

(3) A Tempo, Andante (4) A piacere, Ad Libitum

37. Which of the following is a short piece of music.

(1) Fugue (2) Sonata (3) Prelude (4) Symphony

38. Which of the following scale is similar to Bilawal raga.

(1) C D E F G A B C (2) C D E G A C

(3) C D E b F G A b B C (4) C D E b F G A B C

39. Which of the following Vannama depicts the movement of the majestic elephant carrying the most sacred tooth relic on the Kandyan Procession.

(1) Ukusa Vannama (2) Thuraga Vannama

(3) Gajaga Vannama (4) Hanuma Vannama

40. Which of the following is shown by (♩ = 112) ?

(1) The speed (2) The time (3) The rhythm (4) The beat

සියලු ම හිමිකම් ඇවිරිණි / All Rights Reserved

වයඹ පළාත් අධ්‍යාපන දෙපාර්තමේන්තුව
Provincial Department of Education - NWP

දෙවන වාර පරීක්ෂණය - II ශ්‍රේණිය - 2023
Second Term Test - Grade 11 - 2023

WESTERN MUSIC - II

Time 02 hourS

Name / Index No -:

- **Answer Five questions including question no. 1 and Select two questions from each of the part A and B. Answer on this paper itself**

01.

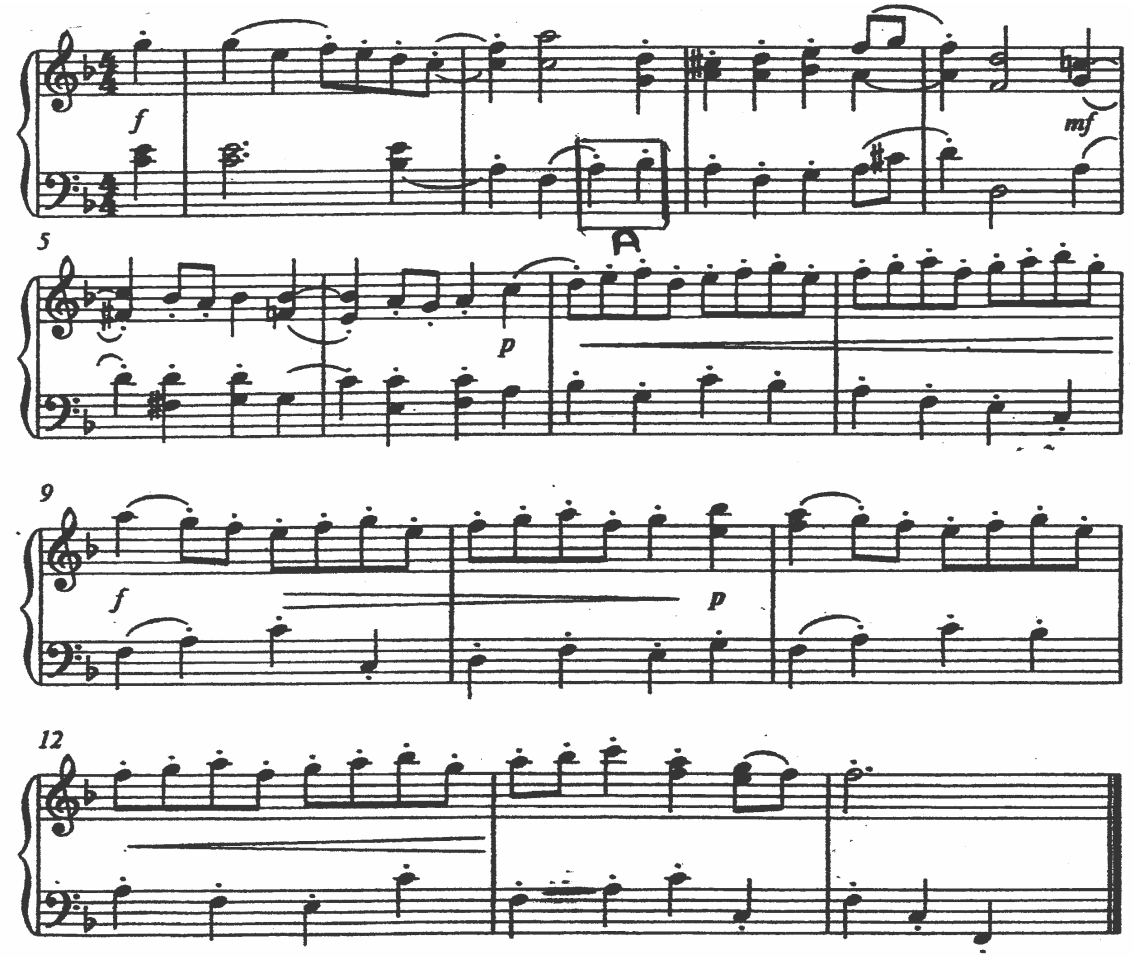

Study the musical extract given below and answer the questions.

(i) This composition was written by a Baroque period composer born in 1685 and died in 1759 write the name of the composer in the correct place of the given score (01 mark)

(ii) State his nationality ..... (01 mark)

(iii) The music extract should be played "fast". Write the appropriate tempo indication at the correct place in the score. (01 mark)

(iv) All the notes in bar 3 can be found in the key of ..... (Major / Minor) (01 mark)

(v) Name it's Relative key ..... (01 mark)

(vi) Describe the time - Signature of this musical extract ? ..... (01 mark)

(vii) Name the inversion of the interval marked with A ..... (01 mark)

(viii) Give the Italian term and English meaning of the following abbreviations (02 marks)

(a) mf ....

(b) p ....

(ix) Melody begins with an Anacrusis (True / False) (01 mark)

(x)

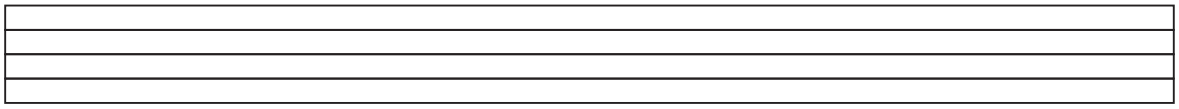

Transpose the Treble part in bar 9 one Octave lower in the Alto clef in half the value (02 marks)

Part - A

- **Answer any two questions.**

02.

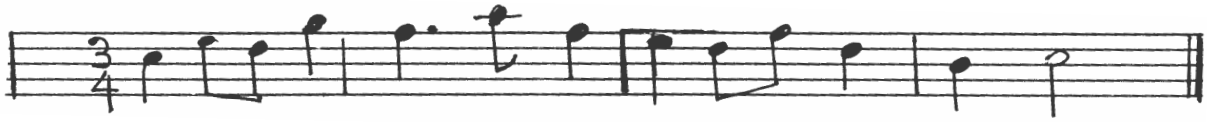

(i) Insert correct clef and accidentals to make this melody sound in E^{b} major (03 marks)

(ii)

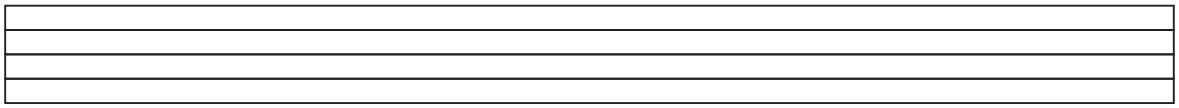

Write in the G clef with key-signature ascending and descending the relative melodic minor scale of A major write the scale in $\frac{6}{8}$ time. Group the notes correctly and mark the Semitones with slurs (05 marks)

(iii)

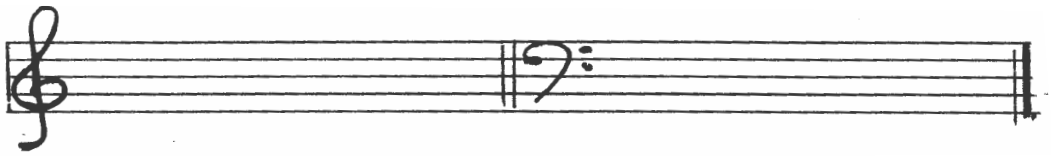

Write the following intervals. (04 marks)

(a) The leading note of C minor and above it a major 6th

(b) Enharmonic Equivalent of A$^{\#}$ and above it a prefect 4th

03. (i) Fill in the blanks. (02 marks)

Common Rondo form Patterns are ..... and .....

(ii) Match the rhythm A with the lyrics at B. (04 marks)

(A)

(i)

(ii)

(iii)

(iv)

(B) (a) At the end of the rainbow there's happiness.

(b) Al most heaven west virginia

(c) Love love changges every thing hands and faces earth and Sky.

(d) Yesterday all my troubles seemed so far away.

A	B
(i)	
(ii)	
(iii)	
(iv)	

(iii) (a) Name the Ornaments in the given extract

(a) (b) (c) (d)

(a) ..... (c) .....

(b) ..... (d) .....

(½ x 4 = 2)

(b) Write out any2 Ornaments as they should be played.

(2 x 2 =4)

04. (i) Fill in the blanks with appropriate answer (1 x 3 =3)

(a) A device or application software that can record, edit or play back music is known as

.....

(b) A standard way of connecting one keyboard with another (or several together) is known as .....

(c) Name the electronic device which can Generate a huge variety of musical sounds and noises .....

(ii)

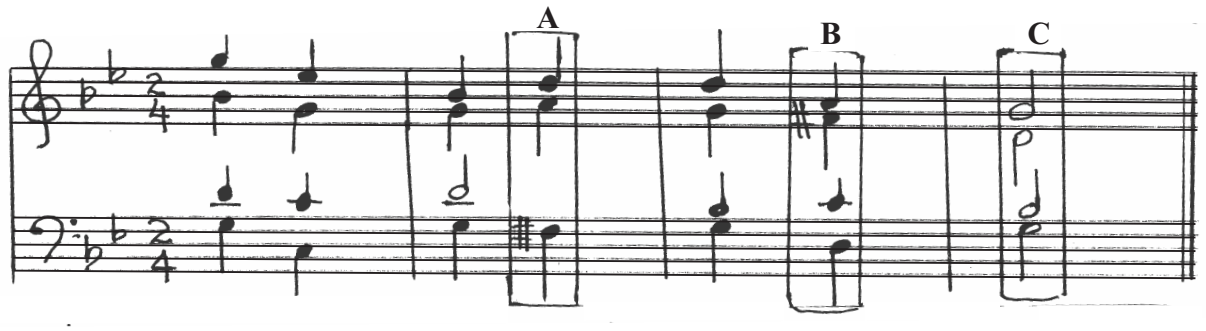

Name the key and describe the chords marked A, B, C (1 x 4 = 4)

key .....

Chord A .....

B .....

C .....

(iii)

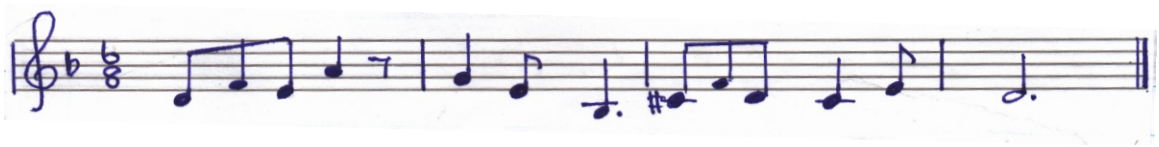

Convert the given western notation to Oriental notation. (05 m)

.....

- **Answer any two questions.**

05.

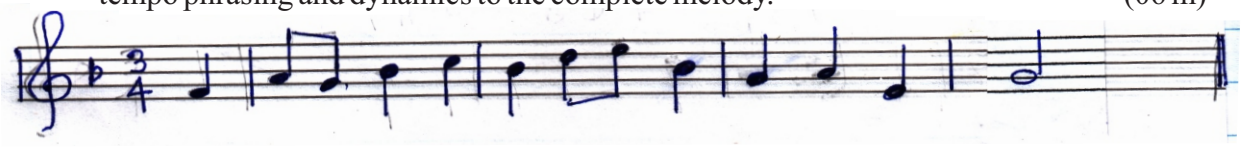

(i) Complete the melody by adding an answering phrase in the same style Add suitable marks of tempo phrasing and dynamics to the complete melody. (06 m)

(ii)

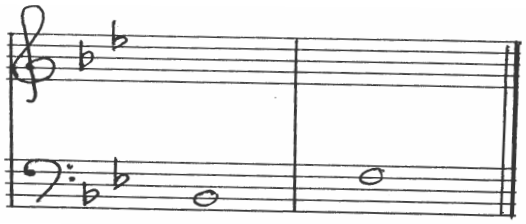

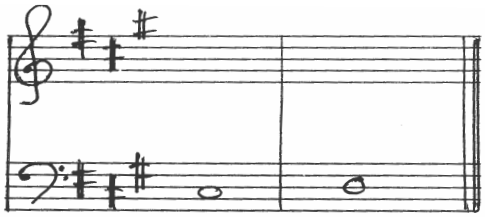

Complete the given cadences (3 x 2 = 6)

Adding S. A. T. and name the cadence with chord indications using Roman numerals

Roman numerals ....

Cadence ....

06.

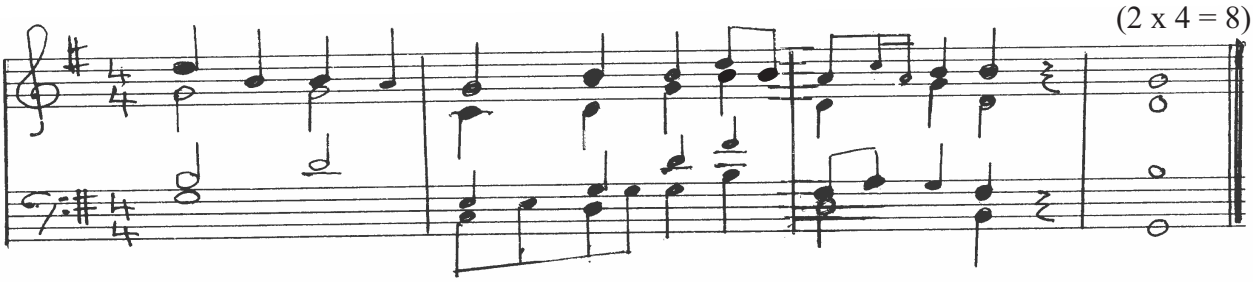

(i) Re-write this musical extract in Open Score Using Treble, Alto, Tenor, and Bass Clefs. (2 x 4 = 8)

(ii)

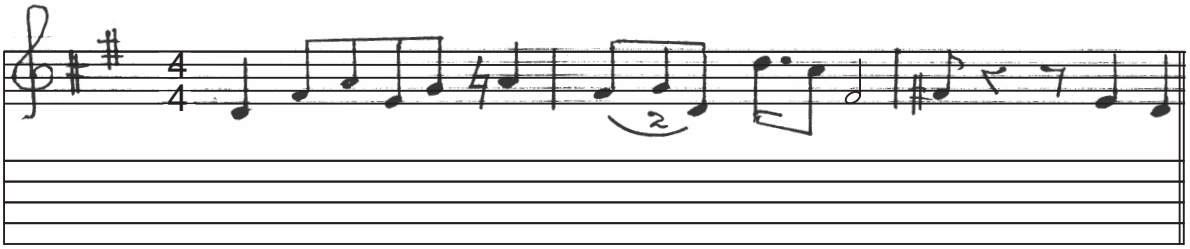

There are 8 errors in the extract given below. Re-write the melody correcting the errors

(½ x 8 = 4)

07. (i) Fill the following cages (½ x 10 = 5)

Type of work	Composer	Composition
		Jupiter
		Moonlight
		Creation
		Aida
		6 Brandenburg

(ii) Write a brief description on one of the above composers (03 marks)

_____

_____

_____

_____

_____

_____

_____

(iii) Answer any 2 of the following. (2 x 2 = 4)

(a) Name 2 instruments of the rhythm section in a Jazz Band

(i) ..... (ii) .....

(b) Name 2 instruments which sounds an octave lower than the written (one from each section)

(1) String .....

(2) Wood-wind .....

(c) Name 2 kinds of Guitars.

(1) ..... (2) .....

Provincial Department of Education North Western Province **SECOND TERM TEST - 2023**

Grade 11 **ANSWER PAPER** **Western Music**

Paper - I

1 -(2)	2 -(3)	3 -(2)	4 -(4)	5 -(2)	6 -(4)	7 -(3)	8 -(1)	9 -(1)	10 -(4)
11-(3)	12 -(1)	13 -(3)	14 -(2)	15 -(1)	16 -(1)	17 -(1)	18 -(2)	19 -(4)	20 -(3)
21-(3)	22 -(4)	23 -(1)	24 -(1)	25 -(3)	26 -(3)	27 -(2)	28 -(2)	29 -(1)	30 -(1)
31-(4)	32 -(2)	33 -(2)	34 -(3)	35 -(4)	36 -(4)	37 -(3)	38 -(1)	39 -(3)	40 -(1)

(Marks 01x40=40)

Paper - II

01.

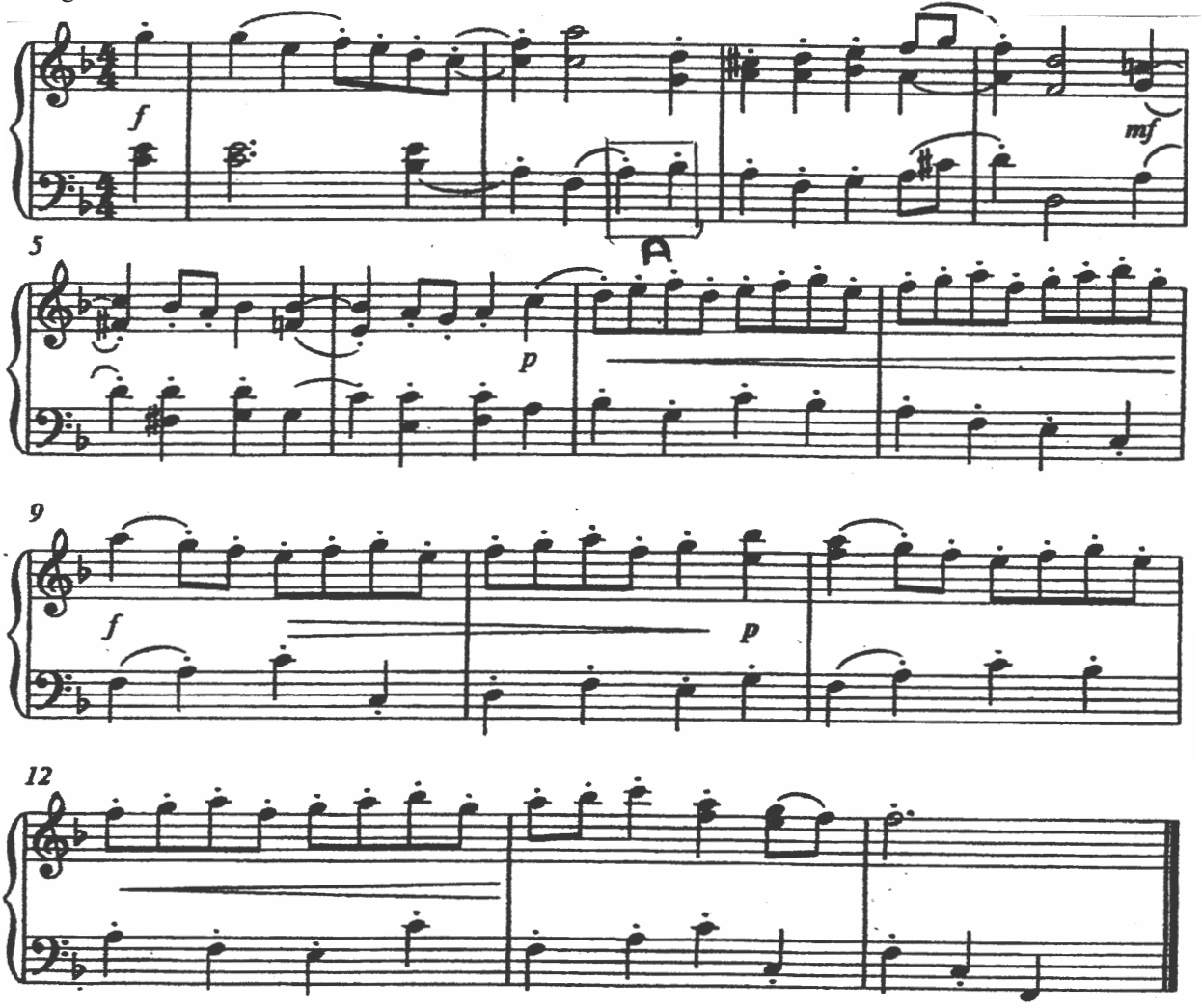

Allegro G. F Handle

(i)

(ii) German

(iii)

(iv) D minor

(v) F major

(vi) 4 crotchet beats in a bar

(vii) Major 7 th

(viii) (a) mezzo forte - moderately loud (b) Piano - Soft

(ix) True

(x)

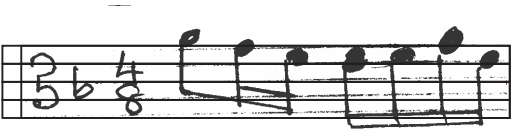

Part A

02. (i)

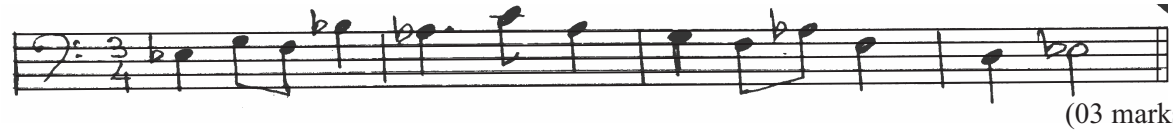

(03 marks)

(ii)

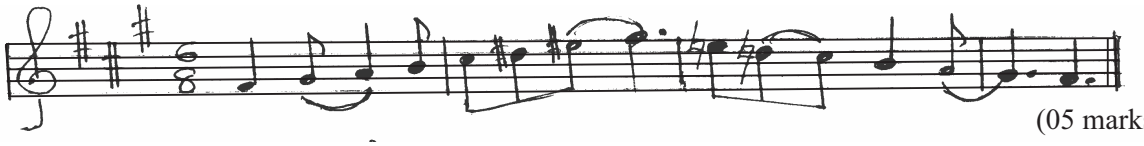

(05 marks)

(iii)

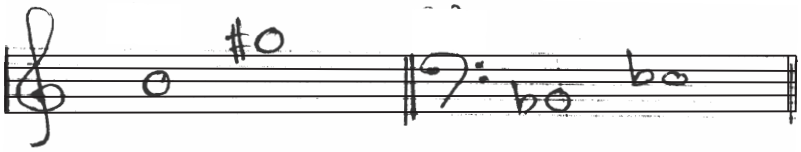

(04 marks)

03. (i) A B A C A and A B A C A B A (02 marks)

(ii)

A	B
(i)	b
(ii)	d
(iii)	a
(iv)	c

(04 marks)

(iii)

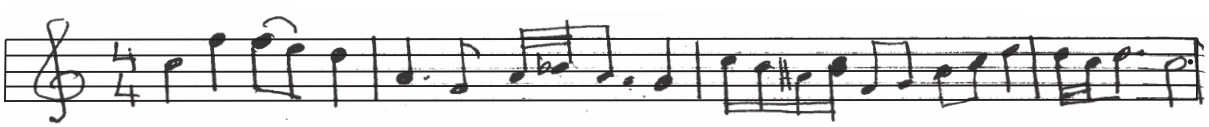

(a) Appoggiatura (c) Turn

(b) Upper mordent (d) Lower mordent (½ x 4 = 02 marks)

(2 x 2 = 04 marks)

04. (i) (a) A Sequencer (b) MIDI (c) Synthesizer (1 x 3 = 03 marks)

(ii) Key G minor (1 x 4 = 04 marks)

(A) Dominant chord first inversion V^b

(B) Dominant Seventh chord V^7

(C) Tonic Chord I

(iii) රි ම ග ධ - + | ප - ග නි - - | රි ම රි රි - ග | රි - - - - - | (05 marks)

(06 marks)

05.

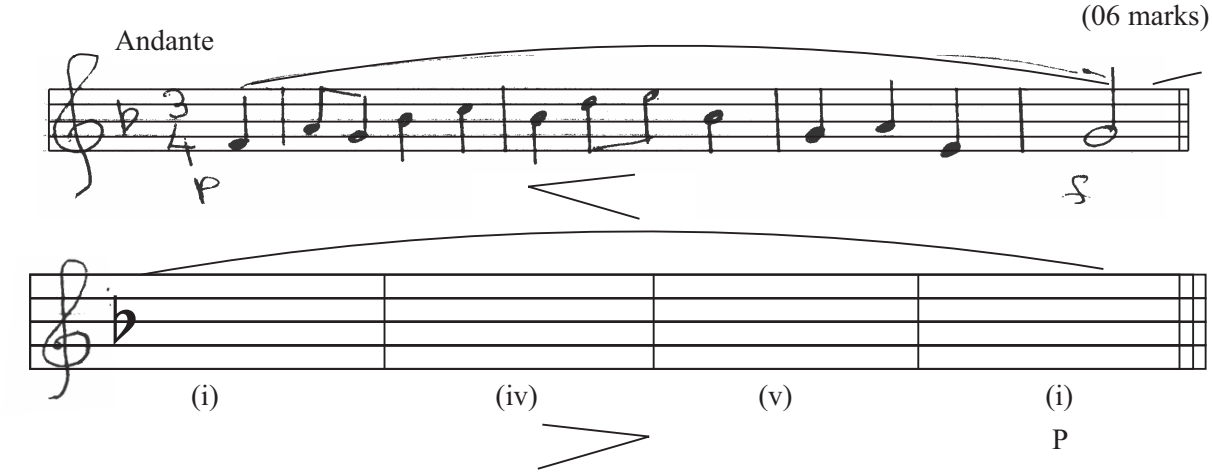

(3 x 2 =6)

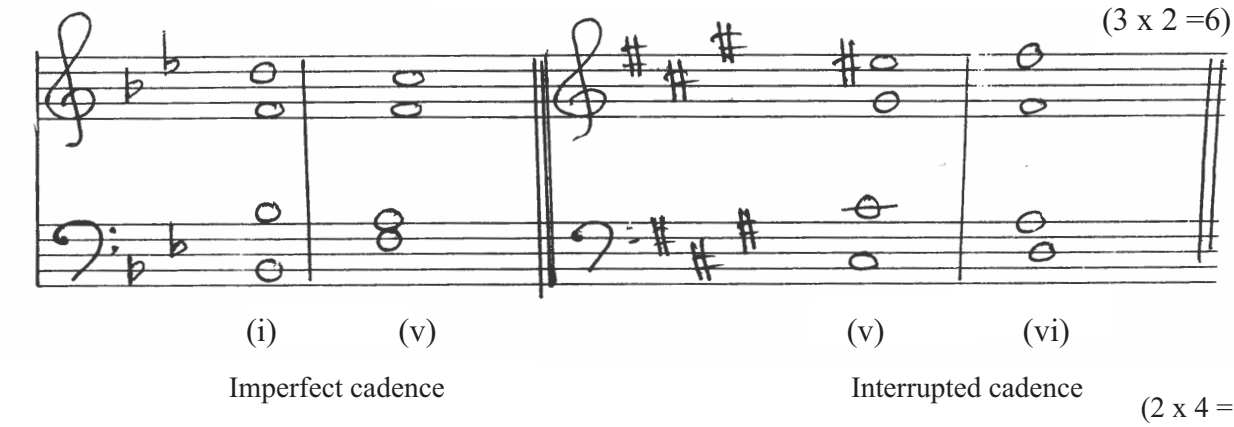

(2 x 4 =8)

06 (i)

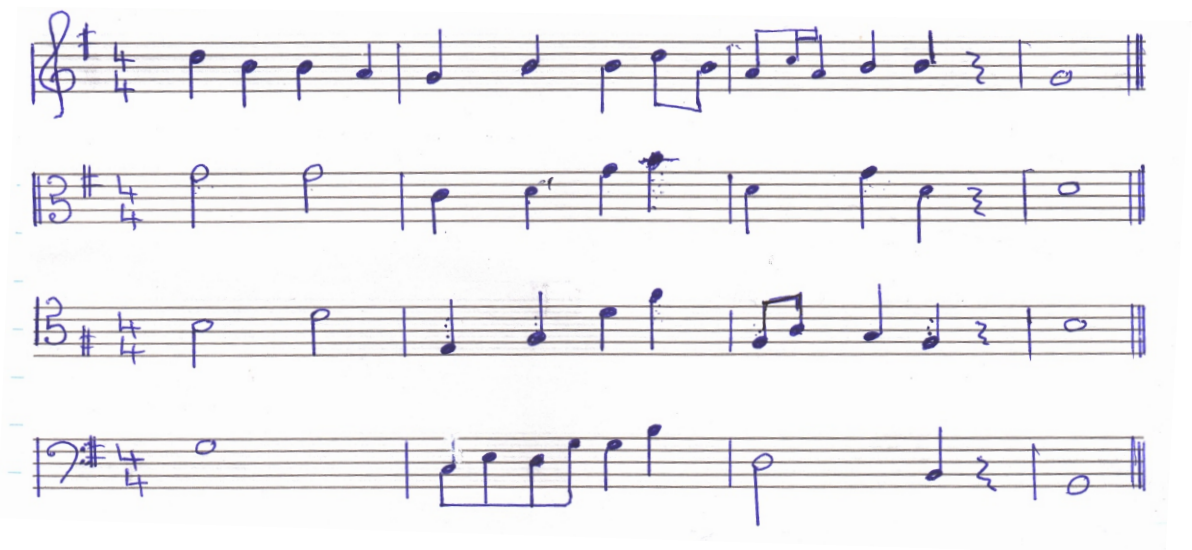

(ii)

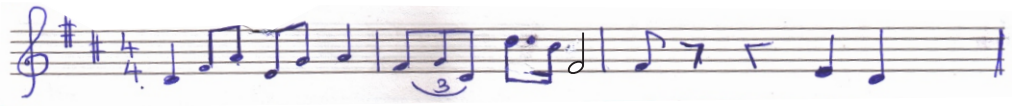

(½ x 8 =4)

07.

(i)

Type of work	Composer	Composition
Symphony	W. A. Mozart	Jupiter
Sonata	L. V. Beethoven	Moonlight
Oratorio	Haydn	Creation
Opera	Verdi	Aida
Concerto	J. S. Bach	6 Brandenburg

(½ x 10 =05)

(ii) (03 m)

(iii) (a) Piano, Guitar, drums, Double bass

(b) (1) String - Double bass

(2) Wood wind - Double Bassoon

(c) (1) Accoustic, Flamenco, Electric, 12 string (2 x 2 =04)

(15) WWW.PastPapers.WiKi (14)

Download Term Test Papers, Short Notes From One Place!

සියලු ම හිමිකම් ඇවිරිණි / All Rights Reserved

වයඹ පළාත් අධ්‍යාපන දෙපාර්තමේන්තුව
Provincial Department of Education - NWP

දෙවන වාර පරීක්ෂණය - 11 ශ්‍රේණිය - 2023
Second Term Test - Grade 11 - 2023

WESTERN MUSIC

One Hour & 30 min.

Name / Index No -:

PRACTICAL TEST

01. Sight reading on teacher's choice (10 marks)
02. Sight singing on teacher's choice (10 marks)
03. Scales - Piano (B^b major / A minor) (10 marks)
04. Scales - Recorder (D minor / F major) (10 marks)
05. Listen and clap 2 phrases given by the teacher (10 marks)
06. Read and clap 2 phrases given by the teacher (10 marks)
07. Prepared Piece - Record
    - ★ Correct notes (02 marks)
    - ★ Time (02 marks)
    - ★ Dynamics (02 marks)
    - ★ Presentation (02 marks)
    - ★ Fluency (02 marks)
08. Choice Piece - any instrument without Recorder
    - ★ Correct notes (02 marks)
    - ★ Time (02 marks)
    - ★ Dynamics (02 marks)
    - ★ Presentation (02 marks)
    - ★ Fluency (02 marks)
09. Song given in the syllabus
    - ★ Pitch (02 marks)
    - ★ Rhythm (02 marks)
    - ★ Plasentation (02 marks)
    - ★ Expression (02 marks)
    - ★ Audibility (02 marks)
10. Listening
    - ★ Identify the Rhythm (02 marks)
    - ★ Identify the Scale (02 marks)
    - ★ Cadences (02 marks)
    - ★ Vannam / Prashesthi (02 marks)
    - ★ Intervals (02 marks)

PAST PAPERS WIKI

(15) WWW.PastPapers.WiKi (15)

Download Term Test Papers, Short Notes From One Place!

LOL.lk
BookStore

විභාග ඉලක්ක
පහසුවෙන් ජයගන්න

ඕනෑම පොතක් ඉක්මනින්
නිවසටම ගෙන්වා ගන්න

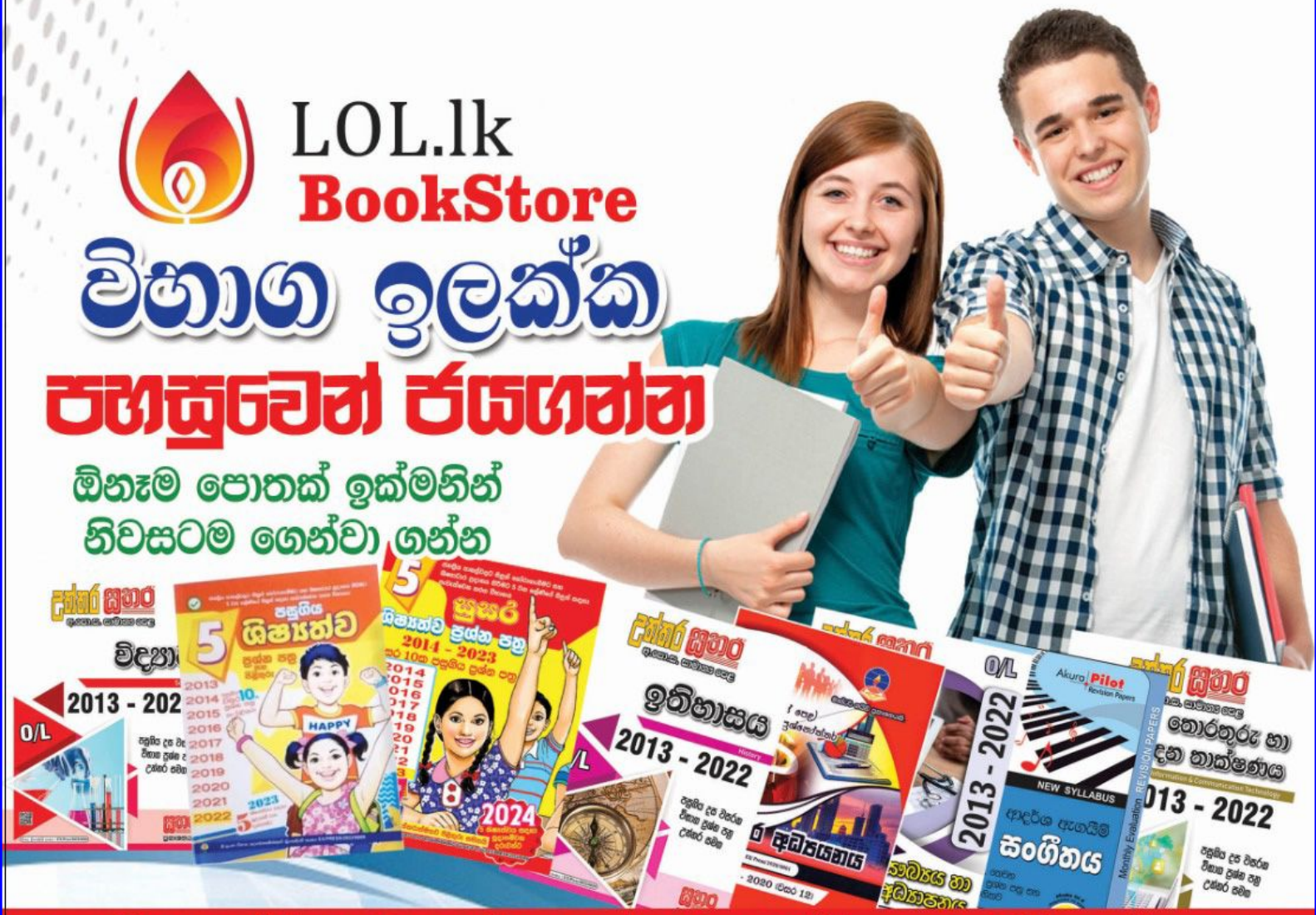

| කෙටි සටහන් | පසුගිය ප්‍රශ්න පත්‍ර | වැඩ පොත් | සඟරා | O/L ප්‍රශ්න පත්‍ර | A/L ප්‍රශ්න පත්‍ර | අනුමාන ප්‍රශ්න පත්‍ර | අතිරේක කියවීම් පොත් | School Book | ගුරු අත්පොත්

pesuru Prakashana Private Ltd. | Akura Pilot | සමනල දැනුම | සඟරා

පෙර පාසලේ සිට උසස් පෙළ දක්වා සියළුම ප්‍රශ්න පත්‍ර,
කෙටි සටහන්, වැඩ පොත්, අතිරේක කියවීම් පොත්, සඟරා
සිංහල සහ ඉංග්‍රීසි මාධ්‍යයෙන් ගෙදරටම ගෙන්වා ගැනීමට

www.LOL.lk වෙබ් අඩවිය වෙත යන්න