Department of Examinations, Sri Lanka

G.C.E. (Ordinary Level) Examination - 2019

34 - Science (New Syllabus)

Marking Scheme

PAPER I

Number of questions	=	40
Marks awarded for the correct answer of each question	=	2
Total marks	=	2 x 40 = 80

PAPER II

Part A

Consists of 4 compulsory questions.

Marks awarded for all correct answers of one question	=	15
Total marks for the 4 questions	=	15 x 4 = 60

Part B

Consists of 5 questions.

Only 3 selected questions must be answered.

Marks awarded for all correct answers of one question	=	20
Total marks for 3 questions	=	20 x 3 = 60

Marks for PAPER I	=	80
Marks for the two parts A and B in PAPER II	=	120
Total Marks	**=**	**200**
Final Marks	**=**	**200 ÷ 2**
	=	**100**

***

Common Techniques of Marking Answer Scripts

It is compulsory to adhere to the following standard method in marking answer scripts and entering marks into the mark sheets.

1. Use a red colour ball point pen for marking. (Only Chief/Additional Chief Examiner may use a mauve colour pen.)

2. Note down Examiner's Code Number and initials on the front page of each answer script.

3. Write off any numerals written wrong with a clear single line and authenticate the alterations with Examiner's initials.

4. Write down marks of each subsection in a △ and write the final marks of each question as a rational number in a □ with the question number. Use the column assigned for Examiners to write down marks.

Example: **Question No. 03**

(i) ..... √ $\frac{4}{5}$

(ii) ..... √ $\frac{3}{5}$

(iii) ..... √ $\frac{3}{5}$

03 (i) $\frac{4}{5}$ + (ii) $\frac{3}{5}$ + (iii) $\frac{3}{5}$ = $\frac{10}{15}$

MCQ answer scripts: (Template)

1. Mark the correct options on the template according to the Marking Scheme. Cut off the marked windows with a blade. Cut off the cages for Index Number and the number of correct options so as to be able to keep the template correctly on the answer script. Cut off a blank space to the right of each options column to mark the answers. Submit the prepared template to the Chief Examiner for approval.

2. Then, check the answer scripts carefully. If there are more than one or no answers Marked to a certain question write off the options with a line. Sometimes candidates may have erased an option marked previously and selected another option. In such occasions, if the erasure is not clear write off those options too.

3. Place the template on the answer script correctly. Mark the right answers with a '√' and the wrong answers with a 'X' against the options column. Write down the number of correct answers inside the cage given under each column. Then, add those numbers and write the number of correct answers in the relevant cage.

Structured essay type and essay type answer scripts

1. Cross off any pages left blank by candidates. Underline wrong or unsuitable answers. Show areas where marks can be offered with check marks.

2. Use the right margin of the overland paper to write down the marks.

3. Write down the marks given for each question against the question number in the relevant cage on the front page in two digits. Selection of questions should be in accordance with the instructions given in the question paper. Mark all answers and transfer the marks to the front page, and write off answers with lower marks if extra questions have been answered against instructions.

4. Add the total carefully and write in the relevant cage on the front page. Turn pages of answer script and add all the marks given for all answers again. Check whether that total tallies with the total marks written on the front page.

Preparation Of Mark Sheets

Except for the subjects with a single question paper, final marks of two papers will not be calculated within the evaluation board this time. Therefore add separate mark sheets for each of the question paper. Write paper 01 marks in the paper 01 column of the mark sheet and write them in words too. Write paper II marks in the paper II Column and right the relevant details. For the subject 43 Art, marks for Papers 01, 02 and 03 should be entered numerically in the mark sheets.

For subjects 21 Sinhala language and literature and 22 Tamil language and literature, paper I marks once entered numerally should be written in words. For the papers II and III enter the detailed marks separately and put the total in each paper in the relevant column.

Final marks for paper I, paper II or paper III should always be rounded off to the nearest whole number and they should never be kept as decimal values.

***

I පත්‍රයේ අභිමතාර්ථ පිළිබඳ හැඳින්වීමක්

විද්‍යාව I ප්‍රශ්න පත්‍රය බහුවරණ ආකෘතියක් අනුගමනය කරන හෙයින් පැයක කාලයක් තුළ දී වැඩි විෂයය ක්ෂේත්‍රයක දැනුම විමසීම පිණිස යොමු කෙරේ. ප්‍රධාන වශයෙන් මෙම ප්‍රශ්න පත්‍රයේ අරමුණු විෂයය ක්ෂේත්‍රය පුරා පැතිරුණ දැනුම පිළිබඳ ව විමසීම ය. එසේ ම බහුවරණ ප්‍රශ්නවල අරමුණ වන්නේ විෂය කරුණු පිළිබඳ ගැඹුරින් විමසීමට වඩා, දැනුම, අවබෝධය සහ භාවිතය වැනි සරල මට්ටම්වලට වැඩි අවධානයක් යොමු කිරීම ය. එහි දී ද ඉගෙන ගත් සුවිශේෂ විෂයය කරුණු පිළිබඳ මතයක් විමසීම කෙරෙහි විශේෂයෙන් යොමු වී ඇත. විශ්ලේෂණය, සංශ්ලේෂණය හෝ ඇගයීම් මට්ටමේ ප්‍රශ්න තිබෙන්නේ ඉතා සුළු වශයෙනි. යම් විෂය කරුණු පිළිබඳ නිවැරදි නිරවුල් දැනුම හා අවබෝධය පිරික්සීම කෙරෙහි ද මෙහි දී අවධානය යොමු වී ඇත.

AN INTRODUCTION TO THE OBJECTIVES OF PAPER I

Science paper I is composed of 40 multiple choice questions. The time allocated for it is one hour. From this paper, it is expected to present questions covering a greater number of units in the syllabus. The number of questions is decided on the basic on the time set a part on the basis of the subject content related to the four main competencies.

In the setting of question, much attention has been paid for the simple wanted abilities such as knowledge, comprehension and application. At the same time, examination of higher order wanted abilities such as analysis, synthesis and evaluation is done to a curtain extent. Attention has been paid to test the correct and clear knowledge on the subject matter. This also aims to gauge whether the students acts logicaly and critically.

සියලු ම හිමිකම් ඇවිරිණි / முழுப் பதிப்புரிமையுடையது /All Rights Reserved]

ශ්‍රී ලංකා විභාග දෙපාර්තමේන්තුව
இலங்கைப் பரீட்சைத் திணைக்களம்
Department of Examinations, Sri Lanka

34 E I

අධ්‍යයන පොදු සහතික පත්‍ර (සාමාන්‍ය පෙළ) විභාගය, 2019 දෙසැම්බර්
கல்விப் பொதுத் தராதரப் பத்திர (சாதாரண தர)ப் பரீட்சை, 2019 டிசெம்பர்
General Certificate of Education (Ord. Level) Examination, December 2019

07.12.2019 / 1300 - 1400

විද්‍යාව I
விஞ்ஞானம் I
Science I

පැය එකයි
ஒரு மணித்தியாலம்
One hour

Note :
- *Answer **all** questions.*
- *In each of the questions **1** to **40**, pick one of the alternatives (1), (2), (3), (4) which you consider is **correct** or **most appropriate**.*
- ***Mark a cross (X) on the number corresponding to your choice in the answer sheet provided.***
- *Further instructions are given on the back of the answer sheet. Follow them carefully.*

1. Liver is a
(1) cell. (2) tissue. (3) organ. (4) system.

2. To maintain the balance of which following cycle is biological fixation important?
(1) carbon cycle (2) nitrogen cycle
(3) phosphorus cycle (4) water cycle

3. Which following quantity is a vector?
(1) displacement (2) distance (3) pressure (4) work

4. Which following molecule is composed of the highest number of atoms?
(1) CH_3CHO (2) CCl_4 (3) H_2SO_4 (4) $CO(NH_2)_2$

5.

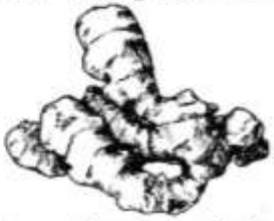

A rough sketch drawn by a student by observing an underground stem during a field study is shown below. To which type of underground stems does this belong?
(1) rhizome
(2) corm
(3) bulb
(4) stem tuber

6. Which of the following structure – function pairs indicates the correct relationship?

	Structure	Function
(1)	blood platelets	production of antibodies
(2)	white blood cells	transport of oxygen
(3)	red blood cells	phagocytosis
(4)	blood plasma	transport of hormones

7. The relative atomic mass of iron is 56. Thus, which of the following statements is the correct statement?
(1) The mass of an iron atom is 56 g.
(2) A mole of iron contains 56 iron atoms.
(3) The mass of 6.022×10^{23} iron atoms is 56 g.
(4) The mass of 56 iron atoms is 6.022×10^{23} g.

8. Which of the following molecules is made of two covalent bonds?
(1) Cl_2 (2) CH_4 (3) HCl (4) H_2O

9. Coordination of movements and equilibrium of the human body are maintained by the
(1) cerebellum. (2) cerebrum.
(3) medulla oblongata. (4) spinal cord.

10. Consider the following statements on various processes taking place in a plant.

A - Plants emit carbon dioxide only during night.
B - Plants emit only oxygen during the day time.
C - Gaseous exchange in plant leaves mainly occurs through stomata.
D - Gases entering the plant leaves diffuse into the cells through intercellular spaces.

Of the statements *A*, *B*, *C* and *D* above, the true statements are,

(1) only *A* and *B*. (2) only *A* and *D*.
(3) only *B* and *C*. (4) only *C* and *D*.

11. The acceleration due to gravity on the Earth's surface is $10\ m\,s^{-2}$. The acceleration due to gravity on the surface of the moon is $\frac{1}{6}$ the acceleration due to gravity of the Earth. If the weight of a man on the Earth is 600 N, how much is his weight on the moon?

(1) 60 N (2) 100 N (3) 360 N (4) 600 N

12. The deficiency of which following vitamin causes anaemia?

(1) vitamin A (2) vitamin B (3) vitamin E (4) vitamin K

13. In which part of the female reproductive system does fertilization occur in human reproduction?

(1) vagina (2) uterus (3) fallopian tube (4) ovaries

14. What is the mass of glucose required to make $500\,cm^3$ of a glucose solution of concentration $1.0\,mol\,dm^{-3}$? (Relative molecular mass of glucose = 180)

(1) 45 g (2) 90 g (3) 180 g (4) 360 g

15.

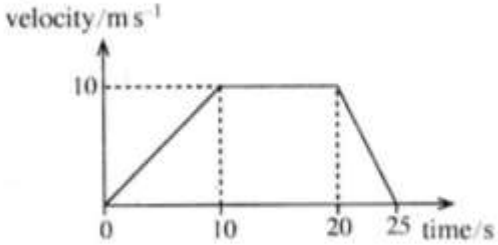

The movement of an object during 25 seconds is illustrated by the velocity-time graph given. Select the correct statement about the movement of the object.

(1) The retardation of the object is $2\,m\,s^{-2}$.
(2) The displacement of the object is zero.
(3) The acceleration of the object is $10\,m\,s^{-2}$.
(4) The object has moved 20 seconds at a velocity of $10\,m\,s^{-1}$.

16. In which part of the alimentary canal is the enzyme lipase added to food?

(1) duodenum (2) stomach (3) oesophagus (4) large intestine

17. Given below is the balanced equation, relating to the decomposition of potassium permanganate ($KMnO_4$).

$$2KMnO_4 \xrightarrow{\Delta} K_2MnO_4 + MnO_2 + O_2$$

How much is the amount of moles of potassium permanganate that should be decomposed to produce 3 moles of oxygen gas?

(1) 1 (2) 2 (3) 4 (4) 6

18.

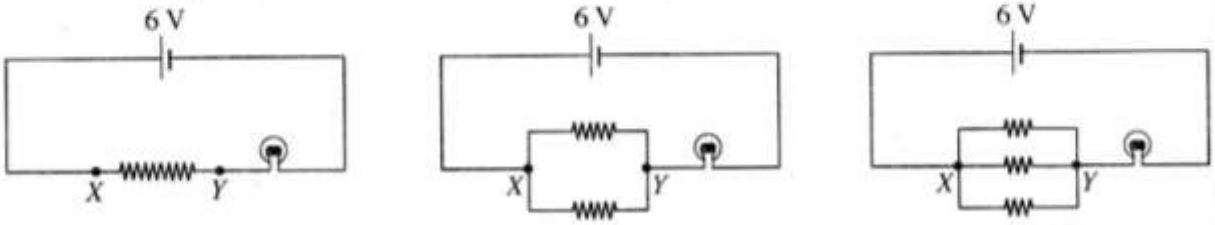

There are three wires of equal length with uniform resistance. Illustrated below are three instances in which the three wires are connected between the points *X* and *Y* in the same circuit where the first wire is connected as it is, the second wire cut into two equal parts and the third cut into three equal parts. (Assume the voltage of battery stays constant.)

Instance 1 Instance 2 Instance 3

The bulb connected to the circuit lights brightest in

(1) instance 1. (2) instance 2. (3) instance 3. (4) instances 2 and 3.

19. Consider the following substances.
   A - solid sodium chloride crystals
   B - molten sodium chloride
   C - aqueous sodium chloride solution

   Which of the above conduct electricity?
   (1) *A* and *B* only (2) *A* and *C* only (3) *B* and *C* only (4) All *A*, *B* and *C*

20.

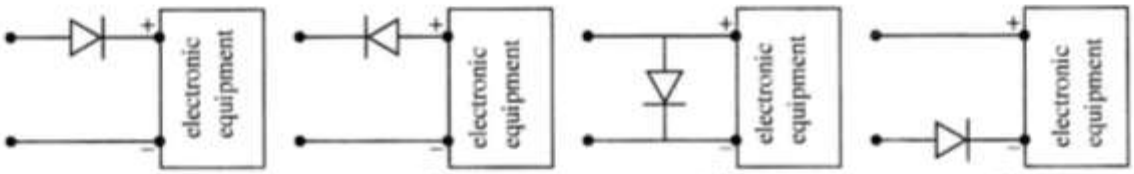

When supplying electricity to an electronic equipment, it may get damaged if the source of electricity is connected to it with the terminals reversed. Which diagram illustrates correctly how a diode should be connected to it to protect the equipment from such a damage?

(1) (2) (3) (4)

21. It was found that an aqueous solution of the compound HA contains H^+ ions, A^- ions, OH^- ions as well as undissociated HA molecules. The pH value of this solution is less than 7. Which of the following statements is true about HA?
   (1) HA is a strong acid. (2) HA is a weak acid.
   (3) HA is a weak base. (4) HA is an acidic salt.

22. Several species of animals and the number of animals belonging to each species identified by a group of students in a environmental study are as follows.

Animal Species	snail	butterfly	spider	leech	scorpion
Number	5	4	3	2	1

   What is the number of animals identified by the students which belong to phylum Arthropoda?
   (1) 7 (2) 8 (3) 9 (4) 10

23. The atmospheric pressure at the sea level is $1 \times 10^5\ N\,m^{-2}$. The area of the tympanic membrane of a man is about $5 \times 10^{-5}\ m^2$. What is the force exerted by the atmospheric pressure on the tympanic membrane?
   (1) 5 N (2) $\frac{1}{5}$ N (3) $\frac{1}{5} \times 10^{10}$ N (4) 5×10^{-10} N

24. The power supplied to the primary coil of a transformer of 100% efficiency is 200 W. If the voltage across its secondary coil is 10 V, what is the current flowing through the secondary coil?
   (1) 10 A (2) 20 A (3) 40 A (4) 50 A

25. Which polysaccharide contained in plant cells helps prevent constipation?
   (1) starch (2) glycogen (3) cellulose (4) lactose

26. What is the constituent mostly present in the urine of a healthy person?
   (1) water (2) urea (3) uric acid (4) salts

27. What is the polymer that contains carbon and hydrogen only as the constituent elements?
   (1) vulcanized rubber (2) polythene
   (3) teflon (4) cellulose

28. What is the equipment that works using the force exerted on a current carrying conductor placed in a magnetic field?
   (1) moving coil microphone (2) electric bell
   (3) transformer (4) direct current motor

29. Select the **false** statement from the following statements.
   (1) Fractional distillation is used to refine mineral oils.
   (2) Steam distillation is used to extract cinnamon oil.
   (3) Solvent extraction is used to extract medicinal extracts and potions.
   (4) Chromatography is used to separate a mixture of volatile components.

- Question numbers **30** and **31** are based on the following balanced equation relating to the complete combustion of ethene (C_2H_4).

$$C_2H_4(g) + 3O_2(g) \longrightarrow 2CO_2(g) + 2H_2O(l) + 1400\,kJ$$

$(H = 1, C = 12, O = 16)$

30. What is the mass of water formed when one mole of ethene is subjected to complete combustion?
(1) 2 g (2) 18 g (3) 36 g (4) 44 g

31.

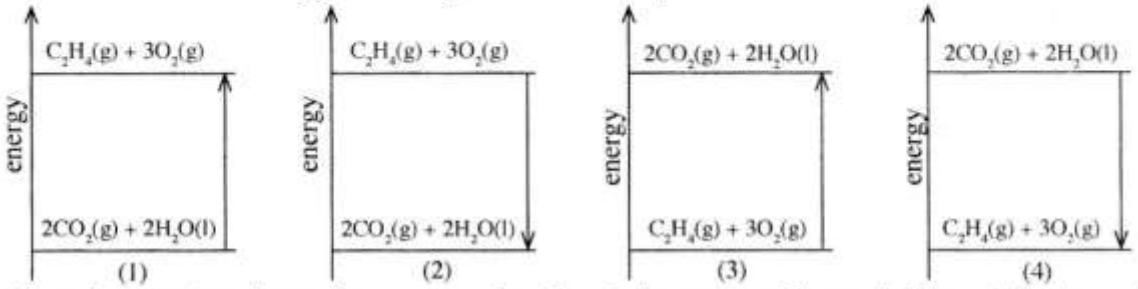

What is the correct energy level diagram for the complete combustion of ethene?

32. There is a greater chance for a man swimming in the water with gas bubbles at the base of a water fall to drown. What is the reason for this?
(1) increase in the upthrust exerted by water (2) decrease in the upthrust exerted by water
(3) dissolving of a greater amount of gas in water (4) decrease in the temperature of water

33. When a sound wave emitted by a loudspeaker propagates through air its
(1) frequency decreases. (2) velocity decreases.
(3) wave length decreases. (4) amplitude decreases.

34. Why is limestone added to the blast furnace during iron extraction?
(1) to reduce the iron ore to iron (2) to increase the temperature in the blast furnace
(3) to remove certain impurities in the iron ore (4) to decrease the melting point of iron

35. Which of the following has the greatest effect on ozone layer depletion?
(1) CFC gases (2) NO_2 gas (3) CH_4 gas (4) CO_2 gas

36. What is the true statement about the $^{20}_{10}Ne$ atom and the $^{23}_{11}Na^+$ ion?
(1) The number of electrons in both is equal.
(2) The number of protons in both is equal.
(3) The number of neutrons in both is equal.
(4) The number of protons in both is greater than the number of neutrons.

37. Which following factor affects the pressure exerted by water on the bottom of a vessel filled with water to a certain height?
(1) volume of water (2) shape of the vessel
(3) area of the bottom of the vessel (4) vertical height of the water column

38. Which of the following cells are multi-nucleate?
(1) red blood cells (2) white blood cells
(3) skeletal muscle cells (4) cardiac muscle cells

39. Boiling and evaporation are the two ways by which liquid water moves into the air as water vapour. Of the following statements connected with them, which is **false**?
(1) Temperature remains constant during boiling as well as during evaporation.
(2) Boiling is a visible process while evaporation is an invisible process.
(3) Speed of wind affects evaporation but does not affect boiling.
(4) Temperature of water remains constant during boiling while decreases during evaporation.

40. The aim of shortening the food mileage is to
(1) direct people more to consume native food.
(2) get an opportunity to consume quality food.
(3) create a greater demand for the locally produced food.
(4) minimize the amount of fuel spent during transport of food.

ශ්‍රී ලංකා විභාග දෙපාර්තමේන්තුව
இலங்கைப் பரீட்சைத் திணைக்களம்

අ.පො.ස. (සා.පෙළ) විභාගය - 2019
க.பொ.த (சா.தர)ப் பரீட்சை - 2019

විෂයය අංකය / பாட இலக்கம்: 34 | විෂයය / பாடம்: Science

I පත්‍රය - පිළිතුරු
I பத்திரம் - விடைகள்

ප්‍රශ්න අංකය / வினா இல.	පිළිතුරු අංකය / விடை இல.	ප්‍රශ්න අංකය / வினா இல.	පිළිතුරු අංකය / விடை இல.	ප්‍රශ්න අංකය / வினா இல.	පිළිතුරු අංකය / விடை இல.	ප්‍රශ්න අංකය / வினா இல.	පිළිතුරු අංකය / விடை இல.
01.	3	11.	2	21.	2	31.	2
02.	2	12.	2	22.	2	32.	2
03.	1	13.	3	23.	1	33.	4
04.	4	14.	2	24.	2	34.	3
05.	1	15.	1	25.	3	35.	1
06.	4	16.	1	26.	1	36.	1
07.	3	17.	4	27.	2	37.	4
08.	4	18.	3	28.	4	38.	3
09.	1	19.	3	29.	4	39.	all
10.	4	20.	1	30.	3	40.	4

විශේෂ උපදෙස් / விசேட அறிவுறுத்தல் } එක් පිළිතුරකට ලකුණු / ஒரு சரியான விடைக்கு **02** බැගින் / புள்ளி வீதம்

මුළු ලකුණු / மொத்தப் புள்ளிகள் **02 × 40 = 80**

පහත නිදසුනෙහි දැක්වෙන පරිදි බහුවරණ උත්තරපත්‍රයේ අවසාන තීරුවේ ලකුණු ඇතුළත් කරන්න.
கீழ் குறிப்பிடப்பட்டிருக்கும் உதாரணத்திற்கு அமைய பல்தேர்வு வினாக்களுக்குரிய புள்ளிகளை பல்தேர்வு வினாப்பத்திரத்தின் இறுதியில் பதிக.

නිවැරදි පිළිතුරු සංඛ්‍යාව / சரியான விடைகளின் தொகை	25	40	I පත්‍රයේ මුළු ලකුණු / பத்திரம் I இன் மொத்தப்புள்ளி	50	80

දෙවන පත්‍රයේ අභිමතාර්ථ පිළිබඳ හැඳින්වීමක්

A කොටස

මෙහි දී විශේෂ අවධානය යොමු වන්නේ විද්‍යාවේ සංකල්ප, මූලධර්ම හා න්‍යායන් පිළිබඳ මෙන් ම සිසුන් හමුවේ නිර්මාණය කරන ලද සිද්ධියක්/අවස්ථාවක් පිළිබඳ ව නිශ්චිත කෙටි පිළිතුරු සැපයිය යුතු අන්දමේ ගැටළු ඉදිරිපත් කිරීමට යි. පන්ති කාමර ඉගෙනුම් ඉගැන්වීම් ක්‍රියාවලියේ ලද දැනුම, අවබෝධය හා ප්‍රායෝගික අත්දැකීම් සිසුන් හමුවේ නිර්මාණය කරන ලද සිද්ධිය/අවස්ථාව පිළිබඳ මතුකරන ලද ගැටළු සඳහා පිළිතුරු සැපයීමට ගලපා ගැනීමත්, කෙටි හා ඍජු පිළිතුරු සැපයීමටත් යොමු කිරීම ව්‍යුහගත රචනා කොටසින් අපේක්ෂා කෙරේ.

B කොටස

මෙහිදී විශේෂ අවධානය යොමු වන්නේ විද්‍යාව පිළිබඳ පන්ති කාමර ඉගෙනුම මෙන් ම ක්ෂේත්‍ර අත්දැකීම් ද පසුබිම් කර සිසුන් හමුවේ නිර්මාණය කරන ලද සිද්ධියක්/අවස්ථාවක් පිළිබඳ ව වඩාත් විවෘත හා විස්තරාත්මක පිළිතුරු සැපයිය යුතු අන්දමේ කොටස් ද ඇතුළත් ගැටළු ඉදිරිපත් කිරීමයි. ගුරු මාර්ගෝපදේශ සංග්‍රහ මගින් යෝජිත ක්‍රියාකාරකම් මූලික කර ගත් ඉගෙනුම් අත්දැකීම් ඔස්සේ ප්‍රගුණ කිරීමට අපේක්ෂිත නිපුණතා/නිපුණතා මට්ටම් කරා යොමු කිරීම මෙ මගින් අපේක්ෂා කෙරේ. එමෙන් ම ලද ඉගෙනුම් අත්දැකීම් නව අවස්ථාවල දී යොදා ගැනීමට හා ප්‍රවර්ධනය කර ගැනීමට ඇති සූදානම මෙහි දී පුළුල් ලෙස ඇගයීමට ලක් කෙරේ.

තව ද විද්‍යාවේ ගතික ස්වභාවය සහ සීමා හඳුනා ගෙන එදිනෙදා ජීවිතයේ අත්විඳින සිදුවීම් ඔස්සේ ලැබෙන තොරතුරු විද්‍යාත්මක නිර්ණායක අනුව ඇගයීමේ කුසලතා වර්ධනය පිණිස ගැටළු ඉදිරිපත් කෙරේ. ස්වභාවික සංසිද්ධි හා විශ්වය පිළිබඳ විද්‍යාත්මක පදනම අවබෝධ කර ගැනීමට අවශ්‍ය නිපුණතා මට්ටම් කරා යොමු කිරීම ද මෙහි දී සිදු කෙරේ. එමෙන් ම ශාරීරික හා මානසික වශයෙන් සෞඛ්‍ය සම්පන්න ජීවන රටාවක් සඳහා විද්‍යා ඥානය යොදා ගැනීමට අදාළ නිපුණතා පිළිබඳ ඇගයීම ද මෙමගින් අපේක්ෂා කෙරේ.

දෙවන පත්‍රය ඇගයීම සඳහා උපදෙස්

01. පිළිතුරු පත් ඇගයීම ආරම්භ කිරීමට පෙර එක් එක් ප්‍රශ්නයකින් තක්සේරු කිරීමට අපේක්ෂා කරන හැකියා කවරේ දැයි හොඳින් අවබෝධ කරගත යුතු ය.

02. එම හැකියා සම්බන්ධයෙන් අපේක්ෂකයා ප්‍රදර්ශනය කළ යුතු ප්‍රවීණතා මට්ටම කුමක් ද යන්න ලකුණු දීමේ පටිපාටිය සාකච්ඡා කරන අවස්ථාවේ දීත්, අනුහුරු කිරීමේ අවස්ථාවේ දීත් පැහැදිලි ව හඳුනා ගැනීම අවශ්‍ය වේ. මෙහි දී ප්‍රදර්ශනය විය යුත්තේ 11 වසර අවසානයේ දී අපේක්ෂකයා ළඟා විය යුතු ප්‍රාප්ති මට්ටම ය. එහි දී ගුරුවරයෙකු වශයෙන් ඔබ සතු අත්දැකීම් ද ඔබගේ ප්‍රධාන පරීක්ෂකවරයා විසින් දෙනු ලබන උපදෙස් හා මඟ පෙන්වීම් ද බොහෝ සෙයින් ප්‍රයෝජනවත් වනු ඇත.

03. ලකුණු පැවරීමේ දී පරීක්ෂකවරුන් අතර සංගත බවක් තිබිය යුතු ය. එකම පිළිතුරකට පරීක්ෂකවරුන් කිහිපදෙනකු විසින් පවරනු ලබන ලකුණු විශාල වශයෙන් වෙනස් වීම වළක්වා ගත යුතු ය. මේ සඳහා පහත සඳහන් ක්‍රියාමාර්ග අනුගමනය කිරීම මැනවි.

I ඉදිරිපත් කොට ඇති ලකුණු දීමේ පටිපාටිය එලෙසම අනුගමනය කිරීම.
II ප්‍රධාන පරීක්ෂකගේ උපදෙස් නිවැරදි ව වටහා ගෙන ඒවා ක්‍රියාත්මක කිරීම.
III විභාග දෙපාර්තමේන්තුව මගින් නිකුත් කර ඇති අත්පොතෙහි සඳහන් ශිල්පීය ක්‍රම ඒ අයුරින් ම භාවිත කිරීම.

II පත්‍රය

A කොටස

අභිමතාර්ථ

OBJECTIVES FOR QUESTION 1

- To examine the ability to cull out data represented graphically
- To inquire into the ability to interprete data presented graphically
- To examine the knowledge about the composition of biogas
- To examine the understanding of waste management principles
- To examine the knowledge with regard to the maximum utilization of natural energy in architecture
- To inquire into the understanding of conservation of energy
- To examine the knowledge about the environmental impact of various chemicals disposed to the environment

OBJECTIVES FOR QUESTION 2

- To examine the knowledge about the modern classification of living organisms on domains.
- To investigate into the ability to identify the animal group when characteristics of the invertebrate groups of animals are given
- To inquire into the ability to identify the aims of setting up an experiment correctly
- To evaluate the skills related to the scientific process

OBJECTIVES FOR QUESTION 3

- To examine the ability to see the relationship between the properties of elements and their placement in the periodic table specifically in relation to period 2
- To inquire into the ability to predict the formulae of compounds formed by the elements located in given places of the periodic table and the nature of their bonds
- To evaluate the ability to understand the characteristics of molecules which can undergo polymerization
- To examine the knowledge relating to the important components of calcium and their main reactions
- To investigate into the ability to recall the test to identify carbon dioxide gas

OBJECTIVES FOR QUESTION 4

A

- To examine the ability to set up an apparatus for a simple activity
- To examine the knowledge on compounding electrical sources
- To inquire into the action of various parts of an electric circuit
- To examine the knowledge about a graphical illustration

B

- To investigate the knowledge about action and reaction
- To inquire into the comprehension of equilibrium of the three parallel forces
- To evaluate the knowledge about the moment of force
- To examine the ability to work out simple calculation relevant to the moment of force

II පත්‍රය

B කොටස

අභිමතාර්ථ

OBJECTIVES FOR QUESTION 5

- To examine the knowledge about the identification of the parts of the heart
- To examine the knowledge on the action of heart
- To examine the knowledge on the cardiac cycle and heart sounds.
- To examine the understanding about the blood circulatory system and the diseases in connection with it
- To evaluate the knowledge of cell division
- To examine the knowledge about the characteristics of a cell subject to meiosis
- To gauge the ability to compare meiosis and mitosis
- To examine the knowledge about the inheritance using a pair of contrasting characteristics
- To examine the ability to construct a punnett square
- To measure the knowledge about the technical terms in heredity

OBJECTIVES FOR QUESTION 6

- To examine the fundamental knowledge about acids
- To evaluate the skill of representing a given reaction by a chemical equation
- To examine the ability to quantify the amount of a product formed by a reaction using formulae / equations
- To evaluate the ability to do chemical calculations manipulating numerical data as appropriate.
- To inquire into the ability to select the appropriate separating technique for a given task
- To examine the skill of setting up apparatus correctly according to need
- To examine the knowledge about the factors affecting the rate of reactions
- To inquire into the ability to identify hydrogen gas experimentally

OBJECTIVES FOR QUESTION 7

A

- To inquire into the knowledge about the major points of a convex lens
- To examine the knowledge about the way the rays travelling through a convex pens behave
- To inquire into the knowledge about the nature of the images formed by a convex pens
- To examine the understanding about the necessary steps of a simple activity

B

- To evaluate the understating with regard to the application of the knowledge about the efficiency of electrical equipment to day-to-day life
- To examine the ability to work out simple calculations

OBJECTIVES FOR QUESTION 8

A

- To inquire into the ability to observe environment
- To examine the ability of arriving at inferences through observations
- To examine the ability to identify the characteristics of organisms through examples
- To gauge the knowledge about dioecious plants
- To gauge the ability to build up food chains
- To inquire into the ability to identify the components of an ecosystem

B

- To examine the ability of using the expression $Q = mc\theta$
- To inquire into how the value of a physical quantity is important for day to day life
- To examine the knowledge about the changes of state

OBJECTIVES FOR QUESTION 9

A

- To examine the ability to identify the ions generated by a given electrolyte and water
- To examine the ability to write the half reactions occurring at the electrodes of an electrolytic cell
- To inquire into the knowledge with regard to the definition of reduction
- To evaluate the ability to identify the products formed during electrolysis

B

- To inquire into the knowledge about the identification of transistor types
- To investigate into how components essential for a circuit are connected
- To examine the knowledge about amplification of signals
- To examine the knowledge about the action of electrical applications

34 - Science

Paper II

①	(A)	(i)			01
		(ii)			01
		(iii)			01
		(iv)			01
		(v)			01
	(B)	(i)	(a)		02
			(b)		02
		(ii)	(a)		01
			(b)		01
	(C)	(i)			01
		(ii)			01
		(iii)			01
		(iv)			01
		මුළු ලකුණු 15			

②	(A)	(i)			04
		(ii)			01
		(iii)			01
		(iv)	(a)		01
			(b)		01
			(c)		01
	(B)	(i)			01
		(ii)			02
		(iii)			03
		මුළු ලකුණු 15			

③	(A)	(i)	(a)		01
			(b)		01
			(c)		01
			(d)		01
			(e)		01
		(ii)			01
		(iii)			02
		(iv)			01
	(B)	(i)			02
		(ii)	(a)		01
			(b)		01
			(c)		01
		(iii)			01
		මුළු ලකුණු 15			

④	(A)	(i)			01
		(ii)			01
		(iii)			01
		(iv)			01
		(v)			01
	(B)	(i)			03
		(ii)			02
		(iii)			01
		(iv)			01
		(v)			01
		(vi)			02
		මුළු ලකුණු 15			

⑤	(A)	(i)			04
		(ii)			01
		(iii)			01
		(iv)			02
		(v)			01
		(vi)			01
	(B)	(i)			01
		(ii)			01
		(iii)			01
	(C)	(i)	(a)		01
			(b)		01
		(ii)	(a)		01
			(b)		02
			(c)		02
		මුළු ලකුණු 20			

⑥	(A)	(i)			01
		(ii)			02
		(iii)			01
		(iv)	(a)		02
			(b)		01
	(B)	(i)			01
		(ii)			01
	(C)	(i)			02
		(ii)			02
		(iii)			01
	(D)	(i)			02
		(ii)			02
		(iii)			02
		මුළු ලකුණු 20			

⑦	(A)	(i)			02
		(ii)			04
		(iii)			02
		(iv)			03
	(B)	(i)			03
		(ii)			02
		(iii)			01
		(iv)			02
		(v)			01
		මුළු ලකුණු 20			

⑧	(A)	(i)			02
		(ii)	(a)		01
			(b)		01
		(iii)	(a)		01
			(b)		01
			(c)		01
		(iv)			01
		(v)			02
	(B)	(i)			02
		(ii)			01
		(iii)			02
		(iv)	(a)		01
			(b)		01
			(c)		01
			(d)		01
			(e)		01
		මුළු ලකුණු 20			

⑨	(A)	(i)			03
		(ii)	(a)		01
			(b)		01
		(iii)			01
		(iv)			01
		(v)			01
		(vi)	(a)		01
			(b)		01
	(B)	(i)			01
		(ii)			03
		(iii)			01
		(iv)			01
		(v)			01
		(vi)			01
		(vii)			02
		මුළු ලකුණු 20			

සියලු ම හිමිකම් ඇවිරිණි / முழுப் பதிப்புரிமையுடையது / All Rights Reserved]

Department of Examinations, Sri Lanka

34 E II

අධ්‍යයන පොදු සහතික පත්‍ර (සාමාන්‍ය පෙළ) විභාගය, 2019 දෙසැම්බර්
கல்விப் பொதுத் தராதரப் பத்திர (சாதாரண தர)ப் பரீட்சை, 2019 டிசெம்பர்
General Certificate of Education (Ord. Level) Examination, December 2019

විද්‍යාව II
விஞ்ஞானம் II
Science II

07.12.2019 / 0830 - 1140

පැය තුනයි
மூன்று மணித்தியாலம்
Three hours

අමතර කියවීම් කාලය - මිනිත්තු 10 යි
மேலதிக வாசிப்பு நேரம் - 10 நிமிடங்கள்
Additional Reading Time - 10 minutes

Use additional reading time to go through the question paper, select the questions and decide on the questions that you give priority in answering.

Index Number: .....

Instructions:
- ***Write your answers in neat handwriting.***
- *Answer the **four** questions in* **Part A**, *in the space provided.*
- *Of the five questions in* **Part B** *answer **three** questions only.*
- ***After answering, tie Part A and the answer script of Part B together and hand over.***

Part A

1.

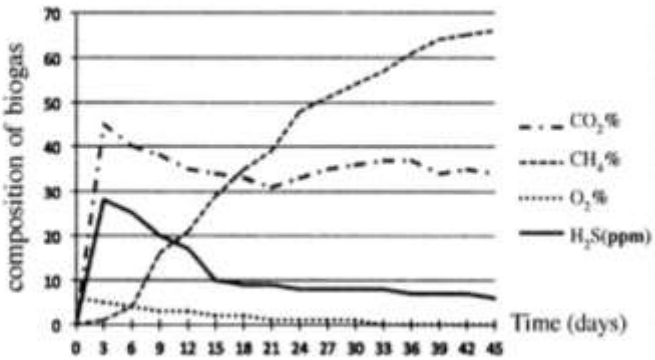

(*A*) Gaseous fuel essential for the laboratory of a school is obtained from a biogas generator. Once in every three days, the composition of four types of gases contained in the biogas produced by it was determined. Those information are presented by the graph.

(i) In which gas has the production gradually increased during the relevant period?
CH_4 / methane ..... **(01)**

(ii) How much hydrogen sulphide was present in the gaseous mixture as per the composition on the 15th day?
10 ppm (No marks if ppm is not mentioned) / 10 parts per million (01)

(iii) Biogas is produced by the action of anaerobic bacteria on plant and animal waste. By the variation of the composition of which gas indicated in the graph is this justified?
O_2 / Oxygen ..... **(01)**

(iv) Of the types of gases shown in the graph, which gas acts as a fuel? ... **CH_4 / methane** **(01)**

(v) Of the waste management principles known as 4R, for which principle is the maintenance of the biogas generator an example? ..... **Recycle** **(01)**

(*B*) (i) Fixing of a larger number of windows is a noticeable feature of the above laboratory building. State **two** aspects each by which it contributes to maintain the conditions (a) and (b) given below.

(a) Creating a favourable environment for the laboratory users
- **ensuring proper ventilation – (relevant idea)** .....
- **lighting the room well (01) or any specific usage of it** .....
- **Maintaining a favourable temperature (relevant idea)** *any 2 of them* **(02)**

(b) Minimizing electricity consumption
- **Minimizing the usage of electric bulbs (01)** .....
- **Minimizing the usage of fans / Minimizing the usage of air conditioners. (01)** .....

(02)

(ii) In this laboratory, electricity is produced as follows to light the electric bulbs.

Step 1: Maintaining under high pressure the steam produced by boiling water by burning biogas.

Step 2: Operating a turbine by spurting steam kept under high pressure.

Step 3: Operating an electric generator by the running turbine.

Complete the following schematic diagram on the conversion of energy relating to the above process.

Chemical energy → Step 01 → Potential energy → Step 02 → (a) kinetic energy → Step 03 → (b) electric energy (02)

(C) Given below are some compounds disposed to the draining gutter and the outer atmosphere during laboratory activities in a certain week.

$Ca(OH)_2$, $K_2Cr_2O_7$, Na_3PO_4, NO_2, SO_2

Of the above compounds, write the compound which is most relevant to each of the following statement on the dotted line given opposite to them.

(i) Contributes to increase the soil pH value $Ca(OH)_2$ / calcium hydroxide ..... (01)

(ii) Causes an increase in the heavy metal composition in underground water $K_2Cr_2O_7$ / potassium dichromate ..... (01)

(iii) Contributes to create an eutrophication state when accumulated in a water body Na_3PO_4 / sodium phosphate ..... (01)

(iv) Contributes to produce photochemical smog as well as acid rain NO_2 / nitrogen dioxide ..... (01)

2.

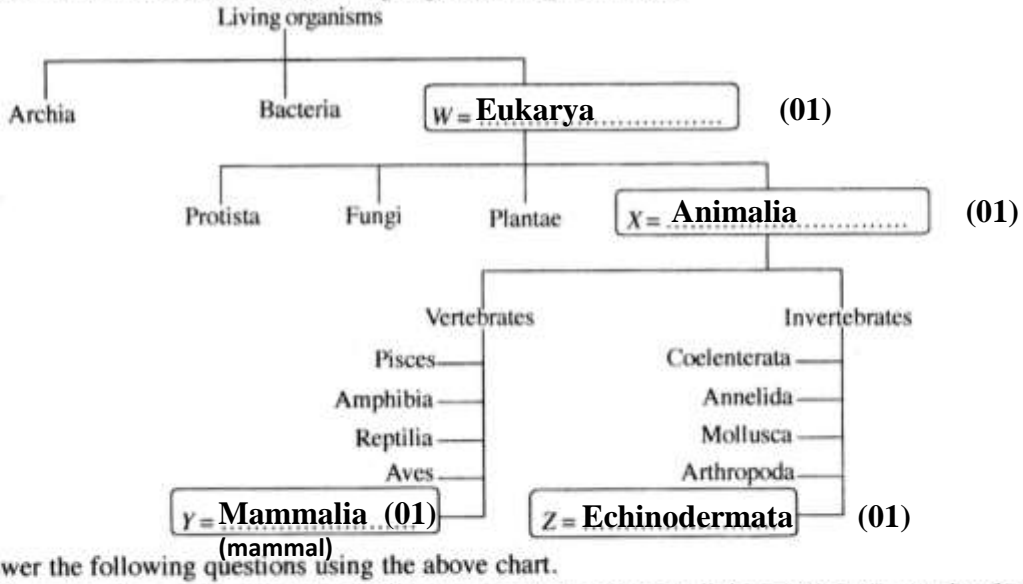

(A) An outline of the classification of living organisms is given below:

15/15

(04)

Answer the following questions using the above chart.

(i) Complete the above chart by writing the relevant group of living organisms on the dotted line in the boxes *W*, *X*, *Y* and *Z*.

(ii) Name the domain to which living organisms **not** sensitive to antibiotics belong.

Archea / Eukarya ..... (01)

(iii) To which kingdom do algae belong? Protista ..... (01)

(iv) A characteristic specific to each group of invertebrate animals shown in the above classification chart is given below. Opposite each characteristic, write the group of animals having that characteristic on the dotted line given.

(a) Bearing soft bodies Mollusca ..... (01)

(b) Division of the body into equal segments Annelida ..... (01)

(c) Existing in two forms polyp and medusa Coelenterata ..... (01)

(03)

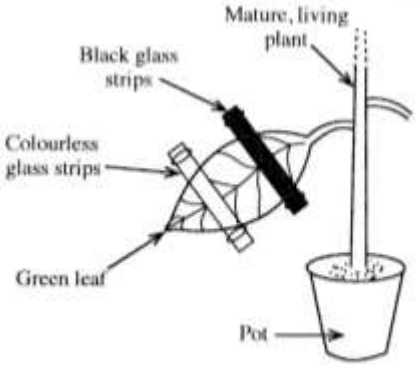

(*B*) A set up arranged by a student to study a factor essential for the photosynthetic process is shown in the diagram. This set up was kept in the dark for 48 hours and then was exposed to light for 5 hours. Afterwards the glass strips covering the leaf were removed and the leaf was tested for starch.

(i) To test which factor essential for photosynthesis was this set up used? (01)

light (Give marks even for sunlight)

(ii) What is the reason for keeping the set up in the dark for 48 hours? to remove starch / to destarch (02) / 00

(iii) Write the colour that can be seen in each of the following parts of the leaf during the test for starch.

Part covered with the black glass strips (light) yellow / (light) brown (01)

Part covered with the colourless glass strips purple / blackish blue/ violet (01)

Part exposed to direct light purple / blackish blue / violet (01)

15 (03)

15

3. (*A*) The symbols of the elements in the second period of the Periodic Table are given in the following table in respective order.

Li	Be	B	C	N	O	F	Ne

(i) Select the symbol of the element relevant to each of the following statements from the above table and write on the dotted line given opposite.

(a) Has the maximum first ionisation energy Ne (01)

(b) Has the minimum electronegativity Li (01)

(c) Diamond is one allotropic (polymorphic) form C (01)

(d) Exists as diatomic molecules with a triple bond between the atoms N (01)

(e) Exists as diatomic molecules as well as triatomic molecules in the atmosphere O (01) (05)

(ii) Write the formula of the compound formed by the combination of the elements Li and O. Li_2O (01)

(iii) From the ions given below, select the cation and anion which the compound formed by the combination of Li and O contains and underline them.

Li^+ (01) Li^{2+} Li_2^{2+} O^- O^{2-} (01) O_2^{2-} (02)

(iv)

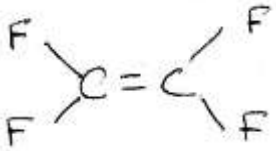

Draw the structure of the simplest monomer molecule which can polymerize and contains only the elements C and F. (01)

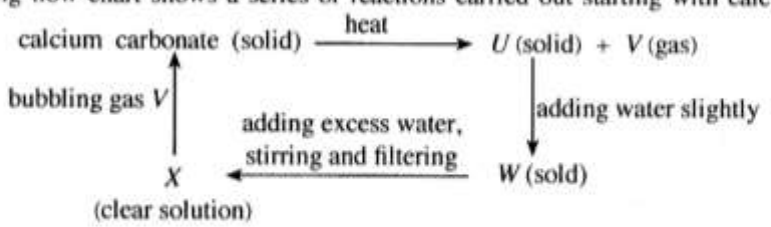

(*B*) The following flow chart shows a series of reactions carried out starting with calcium carbonate.

When gas *V* is bubbled through *X*, the solution turns milky because calcium carbonate is formed as a suspension. This observation is also used as a test to identify gas *V*.

(i) Write the chemical formulae of the compounds *U* and *W*. (02)

U: CaO (01) *W*: $Ca(OH)_2$ (01)

(ii) Delete one word printed in bold so that a correct idea is expressed by each of the following sentences.

(a) Solid U is ~~acidic~~ / **basic**. (01) (b) The bond in the solid U is **ionic** / ~~covalent~~ (01) (03)

(c) The pH value of an aqueous solution of the gas V is **lower** / ~~higher~~ than 7. (01)

(iii) What can be seen when excess of the gas V is bubbled through the milky solution formed by the reaction between X and V? (01)

becomes colourless (Give a free mark)

15/15

4. (*A*) A teacher provided the following materials and equipment to students.

a nichrome wire coil, four dry cells, an ammeter, a switch, a voltmeter, a rheostat, connecting wire

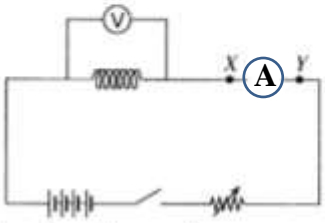

The Figure shows an incomplete circuit diagram of a set up arranged by those students to examine the relationship between the potential difference between the two ends of the nichrome wire coil and the electric current flowing through it. (01)

(i) By what name is the way the dry cells are connected to the circuit known?

In series (01)

(ii) Draw in the circuit diagram the standard symbol of the equipment that should be connected between the terminals X and Y.

(iii) Why is a rheostat connected to this circuit? **to change or control the current / potential difference / voltage** (01)

(iv) State a condition that would result if the switch is kept closed for a long time after completing the circuit correctly.

discharging of the battery/ heating of the coil / increase in temperature / decreasing the electromotive force of the battery / increase in resistance (01)

(v)

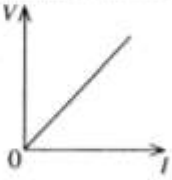

Given here is the graph of V against I drawn using the readings obtained by the experiment. What is the physical quantity represented by the gradient of the graph? (01)

R / resistance

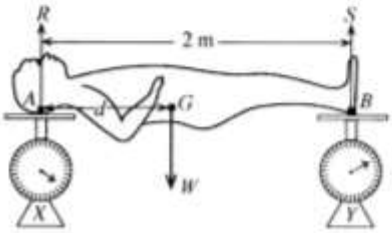

(*B*) The following activity was done by a group of students to find the centre of gravity of a metal statue.

The head and the two feet of the statue were placed on the smooth pans of two identical balances X and Y kept on a horizontal floor as shown in the Figure. The reading in balance X was 250 N and the reading in balance Y was 150 N.

(i) What are the forces acting with regard to the equilibrium of the statue?

W / weight/ gravitational force / perpendicular reaction at A / R, perpendicular reaction at B / S

(01) (01) (01) (03)

(ii) What is the reaction R through the point A and the reaction S through the point B of the statue? (02)

R: **250 N** (01) S: **150 N** (01)

(iii) What is the weight (W) of the statue? **400 N** (01)

(iv) The distance from A to the centre of gravity of the statue G is d. Write the moment of the weight of the statue around point A in terms of d. (01)

W d / 400(N) x d / weight x d (01)

(v) What is the moment of the reaction S around point A?

150 N x 2m / 300 Nm (02)

(vi) The anti-clockwise moment of S around point A is equal to the clockwise moment of weight W around point A. Find the value of d.

400 (N) x d = 300 (Nm) / Wd = 300 (Nm) / d = $\frac{300(Nm)}{400(N)}$ (01)

d = 0.75 m / ¾ m/ 75 cm (01)

15/15

Part B

- Answer only **three** questions from the questions No. **5**, **6**, **7**, **8** and **9**.

5.

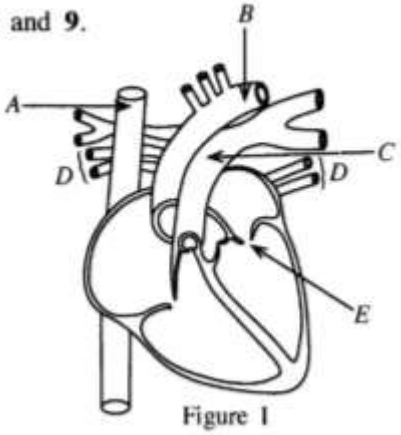

Figure I

(*A*) Figure I presents a sketchy line diagram which shows the internal structure of the human heart.

(i) Name the blood vessels *A*, *B*, *C* and *D* in Figure I.

(ii) When comparing with the composition of the blood flowing through *D*, what is the main difference in the composition of blood flowing through *C*?

(iii) What is the valve named *E*?

(iv) Describe briefly how the characteristic 'lub' and 'dup' sounds heard during the heart beat are generated.

(v)

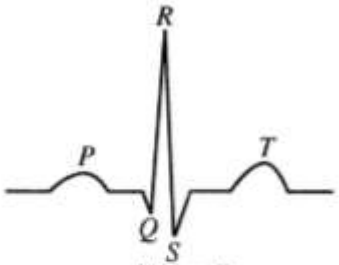

Figure II

Figure II indicates the changes in the potential corresponding to the three stages of the cardiac cycle of a healthy person's E.C.G. Which stage of the cardiac cycle is denoted by *T* in that Figure?

(vi) Heart muscles are weakened by the blockage of the blood vessel supplying blood to them by blood clots. By what name is this ailing condition known?

(*B*) The number of chromosomes in a somatic (body) cell of a mammalian animal species *X* is 40.

(i) What is the number of chromosomes contained in the daughter cells produced by the meiotic division of gamete mother cells of *X*?

(ii) Name a daughter cell type formed by the meiotic division of gamete mother cells of *X*.

(iii) How does a daughter cell formed by the mitotic division differ from a daughter cell formed by meiotic division?

(*C*) (i) The garden pea plant seeds have two shapes, round and wrinkled. The gene giving rise to round seeds is *R* while the gene giving rise to wrinkled seeds is *r*. The genotype of the plant with dominant, homozygous genes for the seed shape is *RR*. Write the genotype for each of the following plant with regard to the seed shape.

(a) Plant with recessive, homozygous genes

(b) Plant with heterozygous genes

(ii) When a pure breeding garden pea plant with round seeds was crossed with a pure breeding garden pea plant with wrinkled seeds, all the F_1 generation plants had round seeds. In the F_2 generation obtained by crossing two plants in the F_1 generation, the ratio of the plants with round seeds to the plants with wrinkled seeds was 3:1.

(a) Write the genotype of the F_1 generation plants.

(b) Construct the Punnett square to indicate the genotype of the plants of the F_2 generation.

(c) Write the genotype ratio of the F_2 generation plants.

(*Total marks* 20)

	(A)	(i)		A- Superior vena cava - (01) B- Aorta - (01) C- Pulmonary artery - (01) D- Pulmonary veins - (01)	04
		(ii)		O_2 concentration is low / CO_2 concentration is high / deoxygenated blood (in blood flowing through C)	01
		(iii)		bicuspid valve / mitral valve	01
		(iv)		'lub' sound – when bicuspid and tricuspid valves close - 01 'dub' sound – when semilunar valves close - 01	02
		(v)		atrial ventricular relaxation / complete cardiac diastoale / intervennig	01
		(vi)		(coronory) thrombosis	01
	(B)	(i)		20	01
		(ii)		Sperm / ovum (egg)	01
		(iii)		(In mitotic cell division) number of chromosomes in daughter cells is equal to that of the mother cell / daughter cells are identical with the mother cells / the changes in chromosomes are rare.	01
	(C)	(i)		a) rr (01) b) Rr (01)	02
		(ii)		a) Rr (01) b) 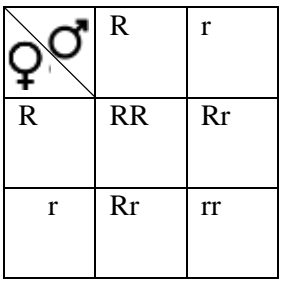 • for mentioning gametes (01) • for completing the table correctly(01) c) RR : Rr : rr (01) 1: 2 : 1 (01) (If the Punnett square is written correctly award two marks for the ration)	03
				Total marks	20

6. (*A*) Acids, bases and salts are three main groups of compounds found in the laboratory.

(i) Explain what an acid is based on how it behaves in water.

(ii) Hydrochloric acid (HCl) is a strong acid while acetic acid (CH_3COOH) is a weak acid. What is the difference between a weak acid and a strong acid?

(iii) By what name is the process of forming a salt and water by the reaction of an acid and a base known?

(iv) (a) Write the balanced chemical equation for the reaction between the base sodium hydroxide and hydrochloric acid.

(b) Write an observation that can be made when the above reaction occurs.

(*B*) Gastric juice contains hydrochloric acid. Antacid tablets given to relieve the discomforts caused by the high acidity in the stomach contain the base magnesium hydroxide ($Mg(OH)_2$).

(i) What is the salt formed during the reaction between hydrochloric acid and magnesium hydroxide base?

(ii) What is the amount of moles of water formed when one mole of magnesium hydroxide completely reacts with hydrochloric acid?

(*C*) A bottle contains 500 cm^3 of an acetic acid solution. The density of the solution is 1.04 g cm^{-3} and the mass of acetic acid contained in this solution is 26 g.

(i) Calculate the mass of the acetic acid solution contained in the bottle.

(ii) Calculate the percentage of acetic acid by mass in the above solution.

(iii) Vinegar is an aqueous solution which contains about 5% acetic acid by mass. The boiling point of acetic acid is 118 °C. Name a technique that can be used to obtain a solution that contains about 10% acetic acid by mass using a sample of vinegar.

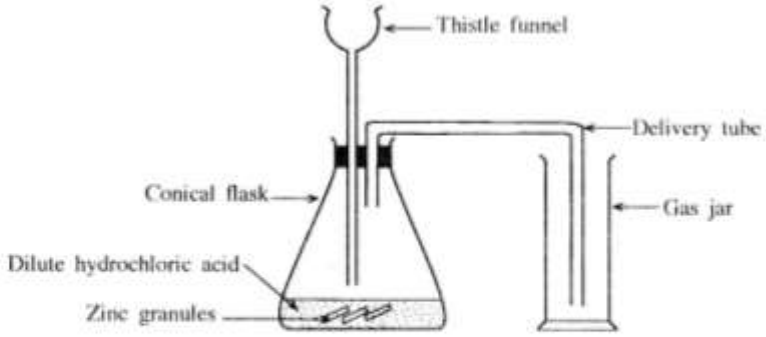

(*D*) A set of apparatus arranged by a student to prepare a sample of hydrogen gas using dilute hydrochloric acid and zinc (Zn) metal is shown below.

(i) Write **two** errors that can be seen in the above set up.

(ii) Suggest **two** measures that can be adopted to increase the rate of the reaction taking place in the conical flask.

(iii) State a test and the relevant observation to confirm that the gas produced by the reaction is hydrogen. (*Total marks* 20)

6	(A)	(i)	compounds that release H^+ / compounds which ionise giving H^+ / dissociate giving H^+ (in an aqueous medium)	01
		(ii)	Strong acids ionise / dissociate completely (in water) 01 Weak acids ionise / dissociate incompletely / partially / slightly (in water) (01)	02
		(iii)	Neutralisation	01
		(iv)	a) $NaOH(aq) + HCl(aq) \longrightarrow NaCl(aq) + H_2O(l)$ 01 01 Physical states are not necessary.	02
			b) increase in temperature / heating of the vessel / emission of heat	01
	(B)	(i)	$MgCl_2$ / magnesium chloride	01
		(ii)	2 (mol)	01
	(C)	(i)	$d = \frac{m}{v} / m = dv$ or $x = 1.04\ (g\ cm^{-3}) \times 500\ (cm^3) = 520\ g$ (01) (01)	02
		(ii)	$\frac{26(g)}{520(g)} \times 100$ (01) $= 5\ (\%)$ (01)	02
		(iii)	vapourisation / evaporation/ simple distillation / fractional distillation	01
	(D)	(i)	• thistle funnel is not immersed in the solution / above the liquid level • Keeping the gas jar upright / using upward displacement of air (downward delivery)	02
		(ii)	• increasing the concentration of acid • using Zn powder instead of Zn granules / increasing the surface area of Zn • heating (the vessel) • using a catalyst *any 2 of them*	02
		(iii)	• Inserting a lighted ekel / lighted splinter (01) • Burns with a 'pop' sound / the flame blows off with a 'pop' sound (01)	02
			Total marks	20

7.

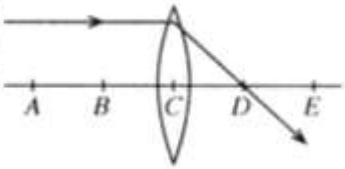

Figure I

(*A*) Figure I below illustrates how a ray of light coming parallel to the principal axis of a glass convex lens travels after refraction. The points *A*, *B*, *C*, *D*, and *E* are marked on the principal axis of the lens so that $AB = BC = CD = DE$.

(i) Name point *C* and point *D*.

(ii)

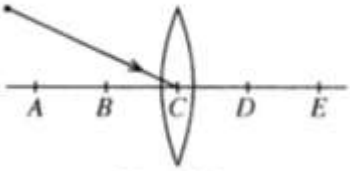

Figure II

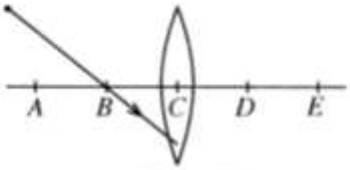

Figure III

Copy the Figures II and III below in your answer script and complete the ray diagrams.

(iii) Consider the image formed of an object placed between the points *A* and *B* in the principal axis of the lens. State **two** characteristics of that image.

(iv) Describe briefly an activity that could be done to find the focal length of a convex lens approximately.

(*B*) A domestically used filament electric lamp is marked 240 V, 60 W while an LED electric lamp lighting with equal brightness to it is marked 240 V, 10 W.

(i) Calculate in joules (J) the amount of electrical energy consumed if the filament electric lamp was switched on for 10 hours.

(ii) How much is the electrical energy in joules (J) consumed if the LED lamp was switched on for 10 hours?

(iii) From the above calculations show that the LED lamp is more advantageous for domestic use.

(iv) The LED lamp mentioned above was lighted for 30 days 10 hours each. Find in kilowatt hours (kWh) the amount of electrical energy supplied to the lamp during this period. ($1\,kWh = 3.6 \times 10^6\,J$)

(v) Of the electrical energy supplied to a filament electric lamp, 40% is lost as heat. In that case what is the efficiency of the lamp?

(*Total marks* 20)

7	(A)	(i)	C- Optical centre (01) D – Focus (01)	02
		(ii)	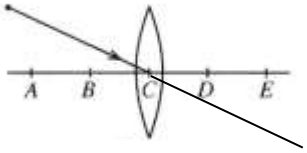 (02/00) 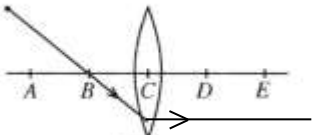 (02/00)	04
		(iii)	• Inverted / magnified / real / located beyound E or beyond 2f or beyond twice the focal length Any 2 of them	02
		(iv)	• Obtain a clear image (01) of a distant object (01) on to a wall / screen. Measure the distance between wall / screen and the lens (01) or • Focus a beam of sunlight (01) until you get a small sharp patch of light on to a paper (01) Measure the distance between the lens and the patch. (01) (if this is illustrated by a diagram give marks for parallel rays, (01) focusing rays (01) and marking the focal lenght (01)	03
	(B)	(i)	$E = Pt$ (01) = 60 x 60 x 60 x 10 / 60W x 10h (01) = 2160000(J) (01) (give all 3 marks for the answer and the substitution without the equation)	03
		(ii)	10 x 10 x 3600 / 10W x 10h (01) = 360000 (J) (01) (Give 02 marks even for the final answer)	02
		(iii)	LED consumes less electrical energy.	01
		(iv)	$\frac{10\times3600\times10\times30}{3.6\times10^6} \Big/ \frac{10}{1000} \times 10 \times 30$ (01) = 3 (kWh) (01)	02
		(v)	60%	01
			Total marks	20

8. (*A*) The following observations were recorded by a group of students conducting a field study on a sunny day in relation to a pond ecosystem.

- ❋ The aquatic plants *Hydrilla*, *Vallisnaria*, *Aponogeton* (Kekatiya) and *Salvinia* are found in abundance in the pond.
- ❋ Gas bubbles are liberated by plants growing submerged in water.
- ❋ Fish in the pond swim moving their fins.
- ❋ A kingfisher catches a fish and flies.
- ❋ A species of small insects comes to the water surface from time to time and moves down again.

(i) Name **two** characteristics of the living organisms according to the above observations.

(ii) (a) Name the gas present in abundance in the gas bubbles liberated by the plants growing submerged in water.
(b) What is the process relevant to the production of that gas?

(iii) (a) Of the aquatic plants observed, which is the dioecious plant?
(b) Why is it called a dioecious plant?
(c) What is the pollinating agent of that plant?

(iv) From the interactions observed by the students, construct a food chain with three links.

(v) As regards the above observations, present **two** facts to justify that the pond can be considered an ecosystem.

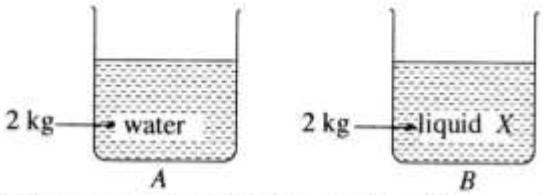

(*B*) *A* and *B* are two identical vessels of negligibly small thermal capacity. *A* contains 2 kg of water of specific heat capacity 4200 J kg °C^{-1} while *B* contains 2 kg of a liquid *X* of specific heat capacity 2100 J kg °C^{-1}. Each vessel is supplied with 8400 J of heat.

(i) Calculate how much will be the increase in the temperature of water contained in vessel *A* when supplied with the above amount of heat?

(ii) How much will be the increase in the temperature of liquid *X* contained in vessel *B* when supplied with the above amount of heat?

(iii) Which of the above liquids is more suitable to be used as a cooling agent? Give reasons for your answer.

(iv) A thermometer was introduced into the vessel *A*. Later, when the vessel was heated continuously, the thermometer reading stopped rising further after the water reached a certain temperature.
(a) By what name is that constant temperature known?
(b) At that instance, what can be observed in the water?
(c) What is the change of state occurring at that instance?
(d) By what name is the heat absorbed at that instance known?
(e) State the reason why the temperature of the liquid stopped rising though heat was supplied continuously.

(*Total marks* 20)

8	(A)	(i)	• Movement • Nutrition • Respiration Any 2 of them	02
		(ii)	a) Oxygen / O_2 (01)	
			b) Photosynthesis (01)	02
		(iii)	a) Vallisnaria (01)	
			b) Staminate and pistillate flowers are born separately. (01)	
			c) Water (01)	03
		(iv)	• Aquatic plants → fish → kingfisher • Aquatic plants → insect → fish • Aquatic plants → insect → kingfisher Any one of the above food chains (Give marks if any plant mentioned in the question is written instead of aquatic plants)	01
		(v)	• There are living and non living components (01) • There are interactions among them (01) (living, living / non -living, non living / living, non - living)	02
	(b)	(i)	$Q = mc\theta$ or 8400 (J) = 2 (kg) x 4200 (J kg^{-1} $^{o}C^{-1}$) x θ (01) $\theta = 1^{o}C$ (01)	02
		(ii)	2 ^{0}C	01
		(iii)	• Water (01) • Rise in temperature is smaller when the same amount of heat is supplied or The specific heat capacity of water is greater (01)	02
		(iv)	a) Boiling point (01)	
			b) Bubbling (air) (01)	
			c) Liquid water turns into water vapour / vapourisation / liquid → gas (01)	
			d) Latent heat (of vapourisation) (01)	
			e) Heat is absorbed for doing work against the intemolecular attractive forces / to break intermolecular bonds / to break hydrogen bonds (01)	05
			Total Marks	20

9.

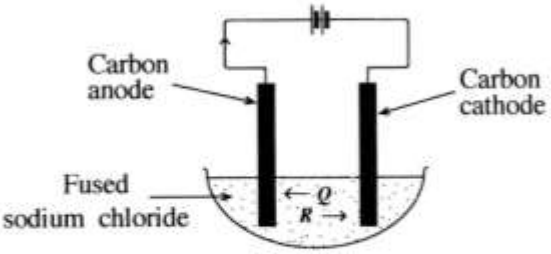

Figure I

(*A*) Figure I and II below illustrate two electrolytic cells arranged to electrolyse fused sodium chloride and an aqueous solution of sodium chloride respectively using carbon (graphite) electrodes.

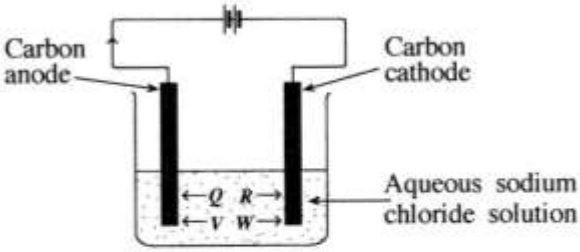

Figure II

The ions *Q*, *R*, *V* and *W* move in the directions indicated by the arrows during electrolysis. Of these the ions *Q* and *R* are common to both cells.

(i) Write the chemical symbols of the ions *Q*, *R* and *W* in order.

(ii) (a) Write the half reaction occurring at the cathode of the cell in Figure I.

b) Why is that reaction known as a reduction?

(iii) Write the half reaction occurring at the anode of the cell in Figure II.

(iv) What metallic electrode can be used instead of the carbon electrodes in the above cells?

(v) In the cell indicated by which Figure does the reaction taking place in the Down's cell during the extraction of sodium happen?

(vi) (a) A few drops of phenolphthalein were added to the solution contained in the cell in Figure II when electrolysis happens in it. State the observation that can be made at that moment.

(b) Explain the reason for the observation you stated.

(*B*) Parts of a public address system are given below.

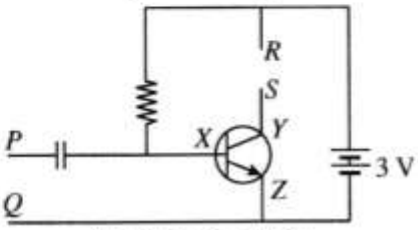

Amplifying circuit

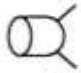
Microphone

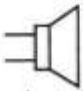
Loudspeaker

(i) What type of transistor is connected to the amplifying circuit?

(ii) Name the terminals marked *X*, *Y* and *Z* in the transistor.

(iii) To which terminals of the amplifying circuit should the microphone be connected?

(iv) Name the phenomenon which converts the sound waves received by the microphone to an electrical signal.

(v) To which points of the amplifying circuit should the loudspeaker be connected?

(vi) What physical quantity connected with the signal given by the microphone is amplified by the amplifying circuit?

(vii) Briefly explain how sound is produced by the loudspeaker when the amplified signal is given to the loudspeaker.

(*Total marks* 20)

* * *

9	(A)	(i)	Q – Cl^- (01) R - Na^+ (01) W – H^+ (01)	03
		(ii)	a) $Na^+(l) + e \rightarrow Na(l)$ (01) (Physical states are not necessary.) b) (Na^+) accepts an electron / It involves gaining electrons. (01)	02
		(iii)	$2Cl^-(aq) \longrightarrow Cl_2(g) + 2e$ or $Cl^-(aq) \longrightarrow \frac{1}{2}Cl_2(g) + e$ Give marks even for writing $2Cl^-(aq) - 2e \longrightarrow Cl_2(g)$ Physical states are not necessary.	01
		(iv)	Pt / Platinum	01
		(v)	In figure I	01
		(vi)	a) (Colourless) solution turns pink (01) b) Formation of NaOH / increase in the OH^- concentration (01)	02
	(B)	(i)	npn	01
		(ii)	X – base / B/b (01) Y– collector / C/c (01) Z - emitter / E/e (01)	03
		(iii)	P and Q	01
		(iv)	Electromagnetic induction	01
		(v)	R and S	01
		(vi)	Amplitude /(Signal) Voltage	01
		(vii)	A force is created on either side of the coil when the coil (in the magnetic field) gets signals. Then the cone vibrates and sound waves are produced. Give marks if this idea is expressed in other words.	02
			Total marks	**20**